Week 3

Fall Review Packet

5 Days of Activities

2nd Grade

Reading
Writing
Math
Other Fun Stuff

Education.com

Helpful Hints

Materials You Will Need:

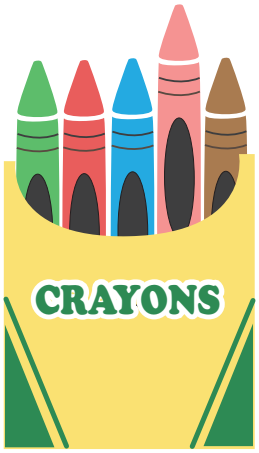

- Pencils and paper
- Colored pencils, markers, or crayons for some of the activities
- Scissors, glue, paper clips, and other materials for some of the activities

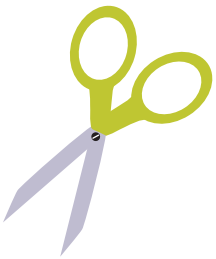

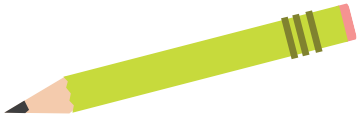

Directions & Tips:

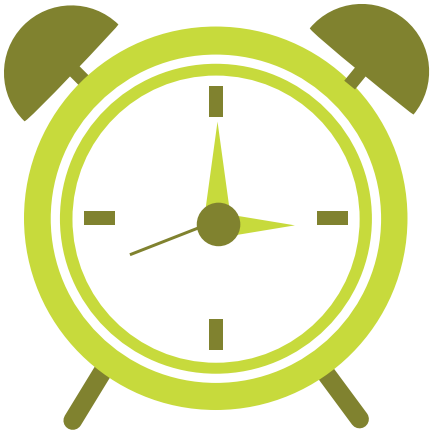

- There is a schedule for each day. You may complete the activities in any order.
- Make sure to plan your time so that you don't let things pile up at the end.
- Read the directions carefully before completing each activity.
- Check off each of the activities when you finish them on the menu.

Activity Menu

	Day 1	Day 2	Day 3	Day 4	Day 5
Reading 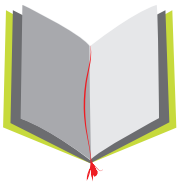	Cause and Effect	Main Idea: Farmers	Picture Clues	Making Inferences	Which Is It?
Writing 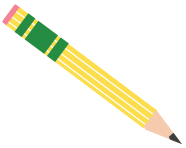	Today I Read...	Informational Writing	Stretching Out Small Moments: Summer	Story Brainstorm: Big Events	Story Starters: Write About Your Family
Grammar 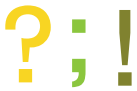	Where Are My Sight Words?	Digraphs: Wh, Sh, Ch, and Th	Syllable Sort	Summer Camp	It's the Opposite
Math 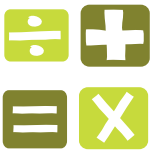	How Long? Determining Relative Length: Shortest to Longest	Measure the Fish Measure-ment Hunt	Circle the Correct Time On the Half Hour: Telling Time with Clockwork Cat	Sushi Chef Make a Picture Graph: At the Bakery	Beginning Bar Graphs: Favorite Sports Create a Bar Graph: Favorite Picnic Spots
Science, Social Studies, & More	Clock Activity Placemat	Mae Jemison Mini Book	Weather Terminology Word Search	Goods or Service?	Who Belongs in the Desert?

Day 1

Reading	Determine the cause or effect for each sentence.
Writing	Write an opinion about a book you read recently.
Grammar	Find the hidden sight words in the word search.
Math	Measure each object with paperclips. Put the items in order from shortest to longest.
Fun Stuff	Practice telling time with the clock placemat.

Name _____ Date _____

CAUSE & EFFECT

A cause is the reason why something happens. An effect is what happens.

Cause		Effect
Because Rachel studied,	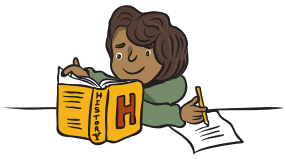	she got an A on her test.

Circle the best way to end each sentence.

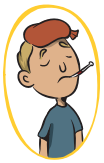

Kevin has a fever

because he caught a virus.

because he stayed home yesterday.

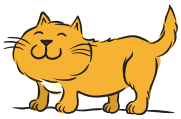

The cat is happy

because she is going to eat.

because she is going to the doctor.

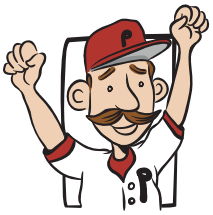

Because the team won the game,

the fan was hungry.

the fan was happy.

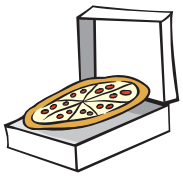

The family ordered a large pizza

because they forgot to make dinner.

because they were full.

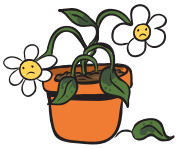

Because the flowers were not watered,

they were strong and healthy.

they were dry and weak.

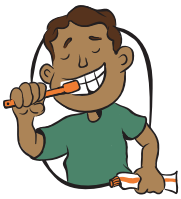

Because Joe always brushed his teeth,

he had to see the dentist often.

he never had a cavity.

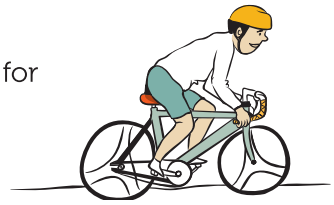

The man went for a bike ride

because the weather was good.

because he was tired.

© 2007 - 2020 Education.com

Name: _____

TODAY I READ...

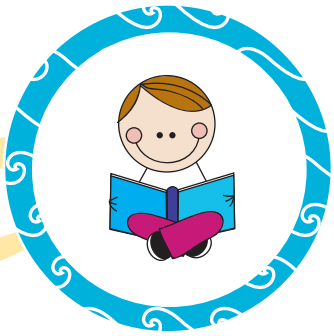

We usually have an **opinion** about the books we read.
Think about a book you read recently, and write your opinion about it.
Make sure to write the title, and think of reasons why you think or feel the way you do about the book.

Today I read a book called

_____

The book was about

_____

I think the book was _____ because

_____

I also think the book was _____ because

_____

I think you should _____

this book!

© 2007 - 2020 Education.com

Where Are My Sight Words?

Name _____ Date _____

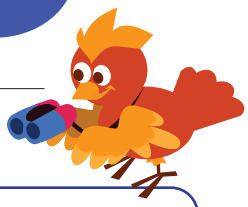

Find and circle all the words from the word list below.

E	K	B	G	E	T	Y	E	S
O	W	E	B	I	G	E	J	H
T	E	F	K	W	U	L	U	E
W	N	O	E	O	B	L	M	A
O	T	R	E	R	E	O	P	A
N	S	E	G	K	E	W	A	A
E	I	S	I	W	N	O	N	T
E	X	S	R	O	T	O	O	W
E	E	N	L	E	E	L	A	O

Word List

big	one	work	get
yellow	jump	too	been
two	girl	she	went
six	before	on	yes

© 2007 - 2020 Education.com

Name _____ **How Long?** Date _____

You can use s to measure.

This pencil is 4 s long.

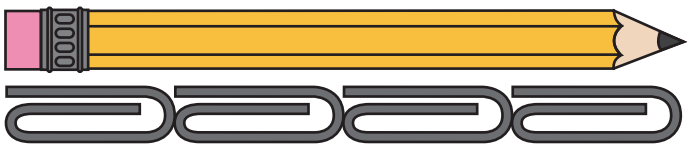

Use a real to measure each picture.

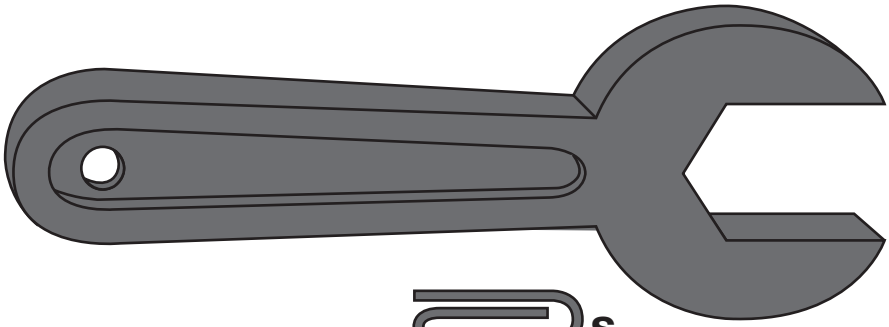

_____ s

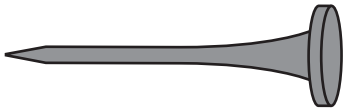

_____ s

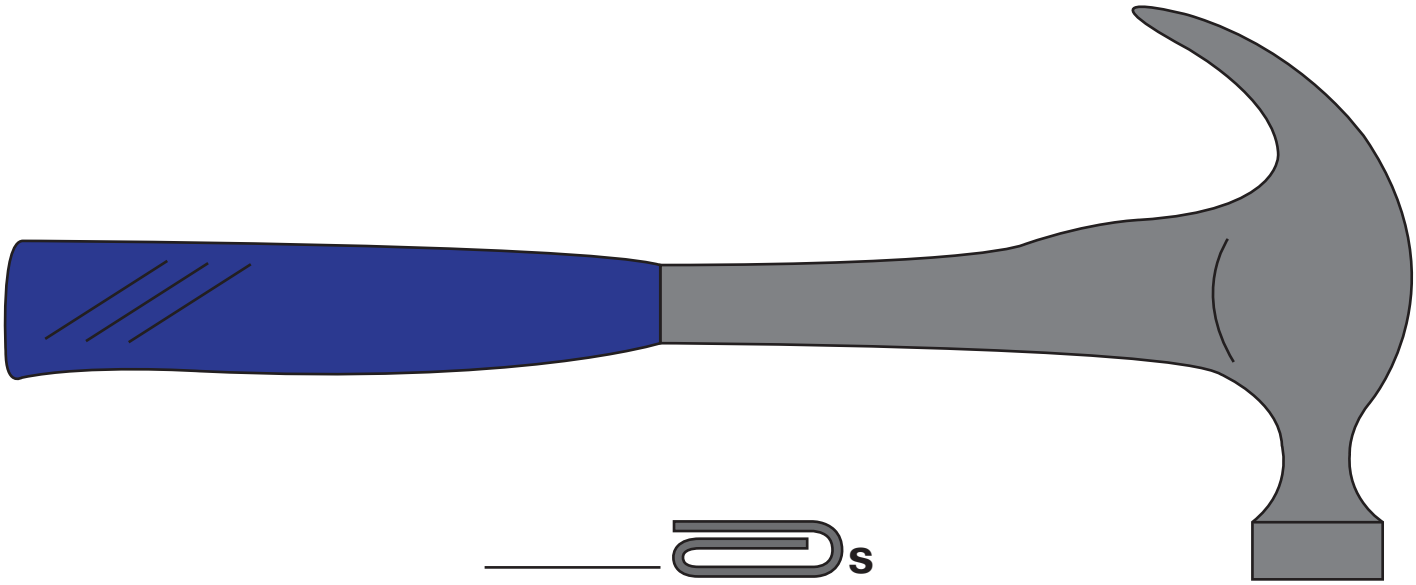

_____ s

Find these objects around your house. Use your s to measure them!

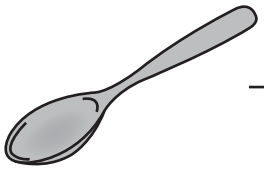

_____ s

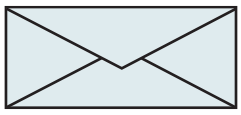

_____ s

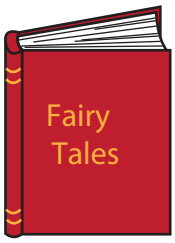

_____ s

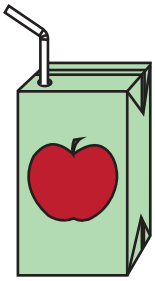

_____ s

© 2007 - 2020 Education.com

Name _____ Date _____

Determining Relative Length:

Shortest to Longest

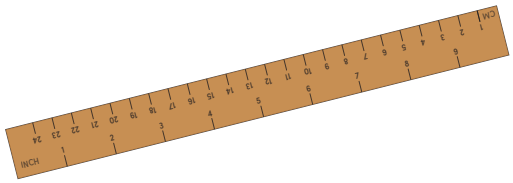

Number each set of three items from 1 to 3, 1 being the shortest and 3 being the longest. Write the numbers in the boxes below each item.

Hanger

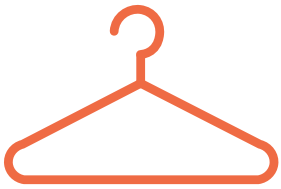

Stapler

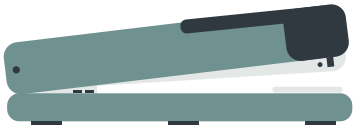

Bathtub

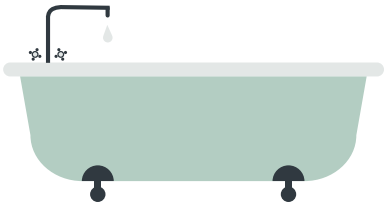

Spoon

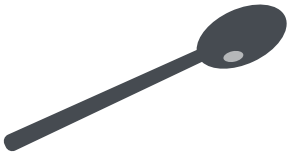

Baseball bat

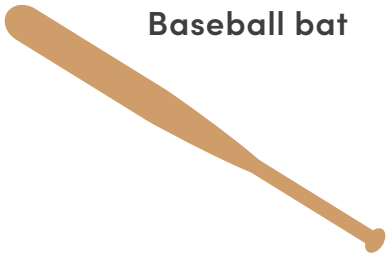

Toaster

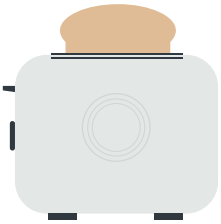

Key

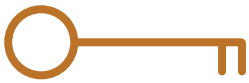

Sunglasses

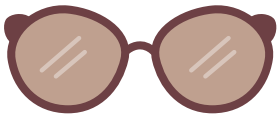

Bed

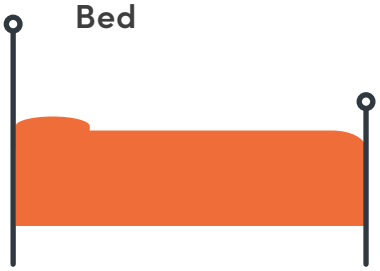

© 2007 - 2020 Education.com

What time is it?

Let's practice telling time with this Clock Placemat.
Use a fork for the hour hand
and a spoon for the minutes hand.

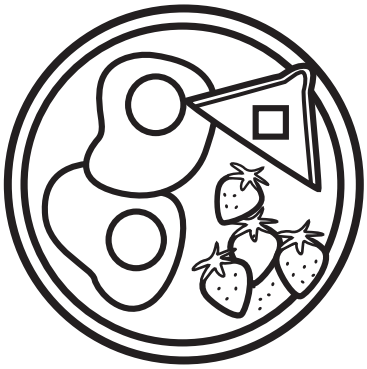

What time do you eat breakfast?

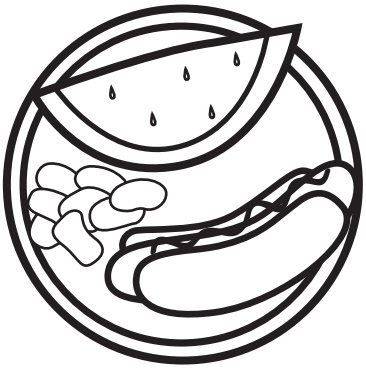

What time do you eat lunch?

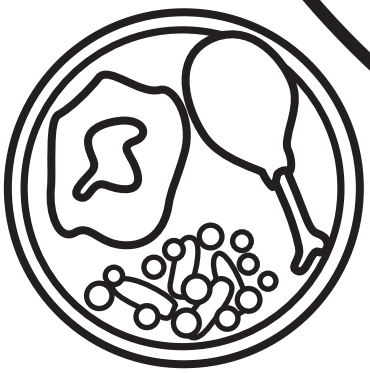

What time do you eat dinner?

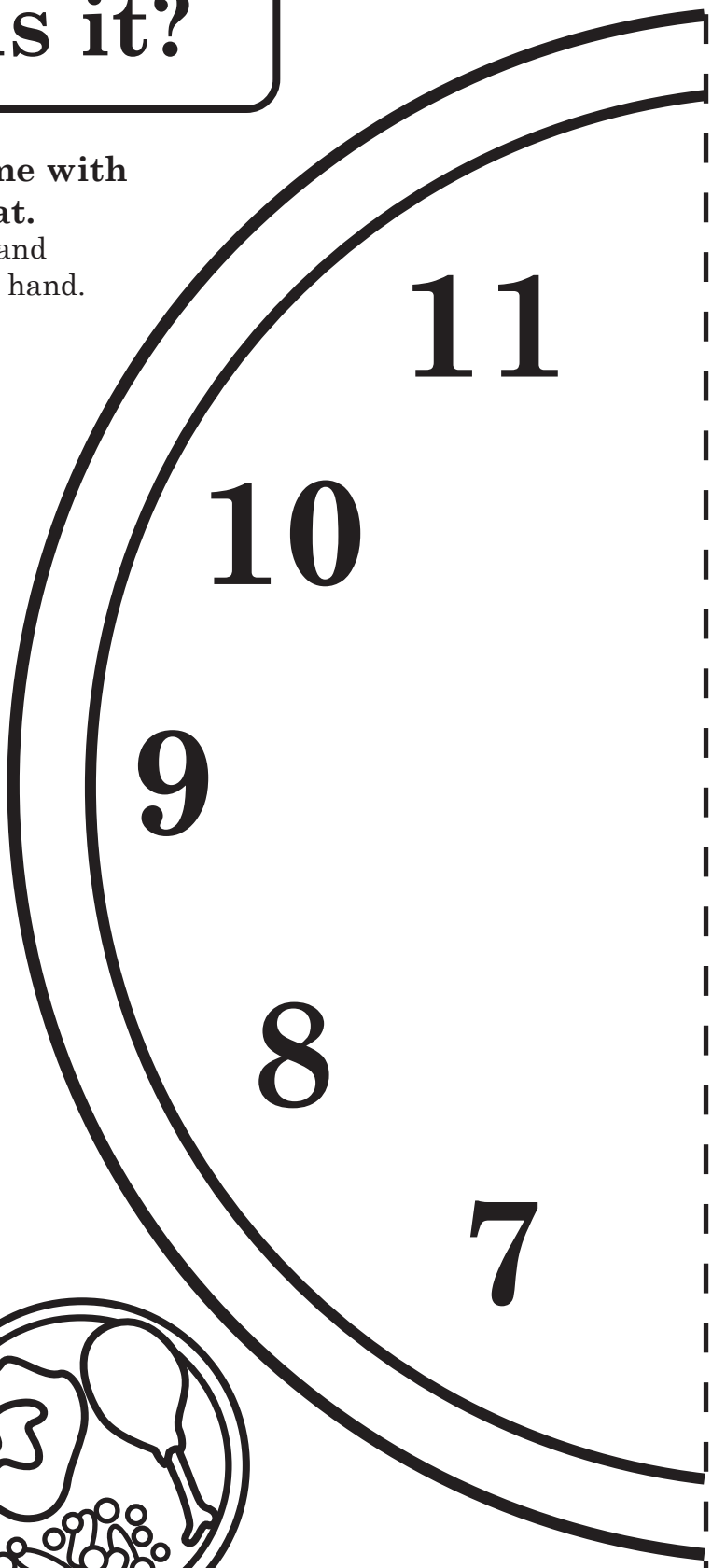

Cut along the dotted line, then line up with the second page and tape or glue them together to make your placemat!

Education.com

Find worksheets, games, lessons & more at education.com/resources

© 2007 - 2020 Education.com

Tape or glue first page here.

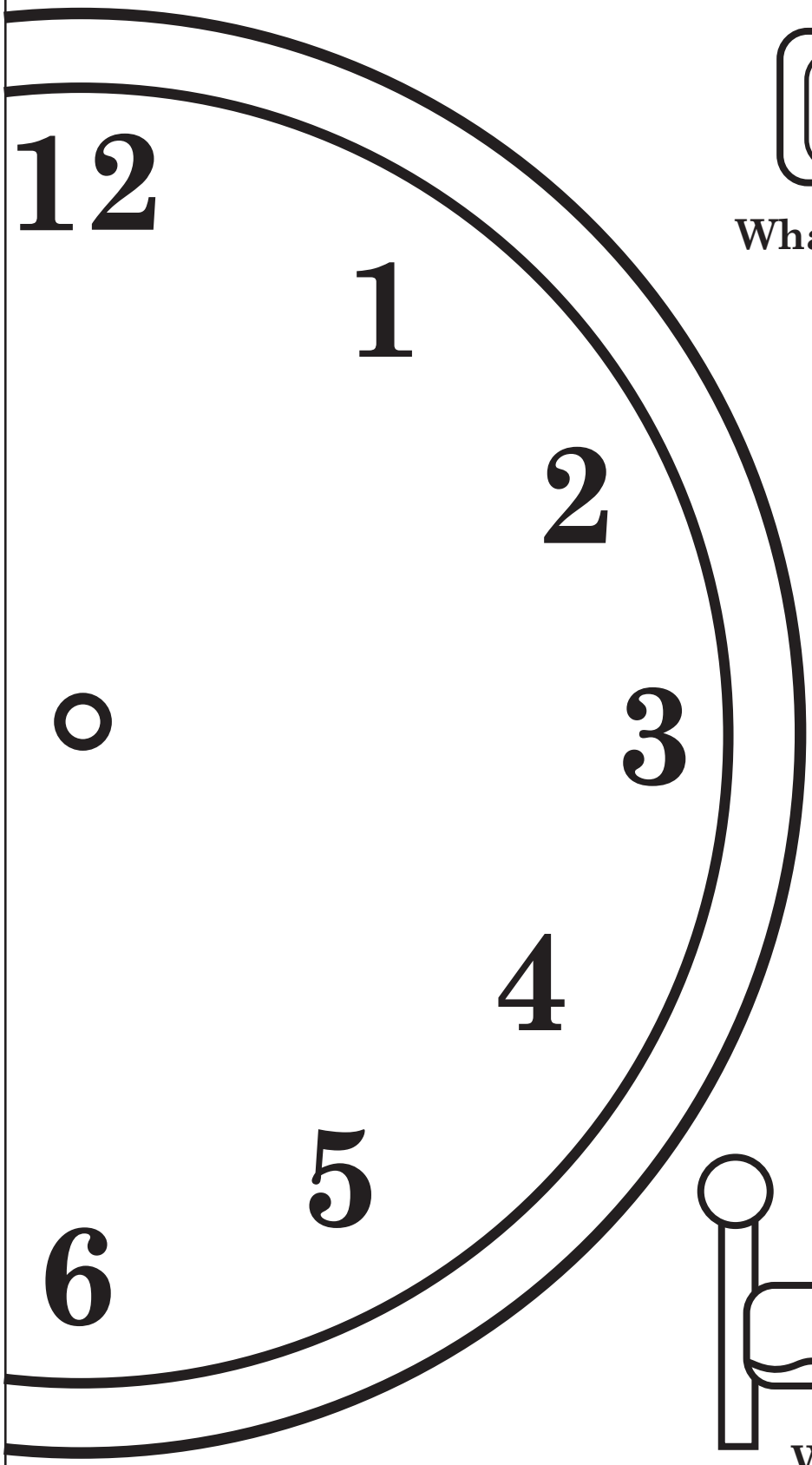

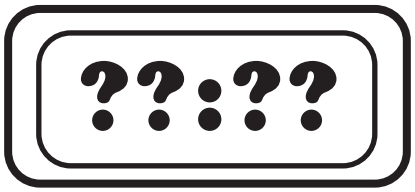

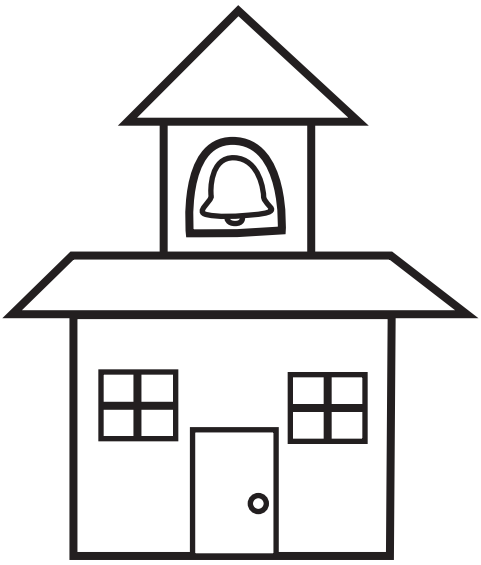

What time is it now?

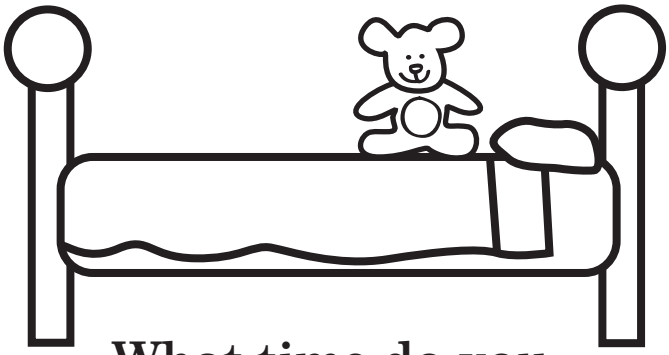

What time do you go to school?

What time do you go to sleep?

© 2007 - 2020 Education.com

Day 2

Reading	Cut out the sentences and put them in order.
Writing	Write about a topic you know a lot about and include key details and facts.
Grammar	Learn about common digraphs and identify words with the same digraph sound.
Math	Estimate the length of each fish. Then measure the fish in inches or centimeters. Go on a measurement hunt and look for objects that are shorter than one foot, about one foot, and longer than one foot!
Fun Stuff	Create your own book all about Mae Jemison!

Name: _____ Date: _____

Main Idea: Farmers

Read each sentence. Cut the sentences out and decide which sentence is the main idea and which are the supporting details. Glue the sentences in order in the boxes provided.

Main Idea:

Supporting Detail 1

Supporting Detail 2

Supporting Detail 3

Farmers plant vegetable seeds in the fields.

People buy the vegetables and eat them.

Farmers grow vegetables that people buy and eat.

Farmers harvest the vegetables.

© 2007 - 2020 Education.com

Name: _____ Date: _____

Informational Writing

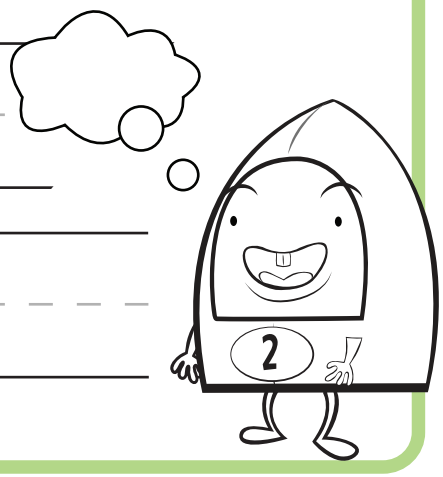

Think about a topic you know a lot about. Write about your topic below, using key details and facts.

© 2007 - 2020 Education.com

Name _____ Date _____

Digraphs: Wh, Sh, Ch, and Th

Digraphs are two letters that make one sound when joined together. Some examples are wh, sh, ch, and th.

Directions: Say the word in the left box. Use the picture to help you. Then, read the words in the right box. Circle the word that has the same digraph sound as the word on the left.

wheel	clown	whistle	hat
shelf	spin	dog	wish
cheese	hand	sun	chair
thumb	pie	flute	thorn
sheep	bone	ship	kite
whale	nose	cook	where
chicken	chalk	book	bag
that	mat	up	thanks
shadow	beet	shower	doll
change	pig	hike	cherry

© 2007 - 2020 Education.com

Name _____ Date _____

Measure the Fish!

Be sure to print at 100%.

Estimate the length of each fish. Then cut out the ruler to measure each fish in inches or centimeters.

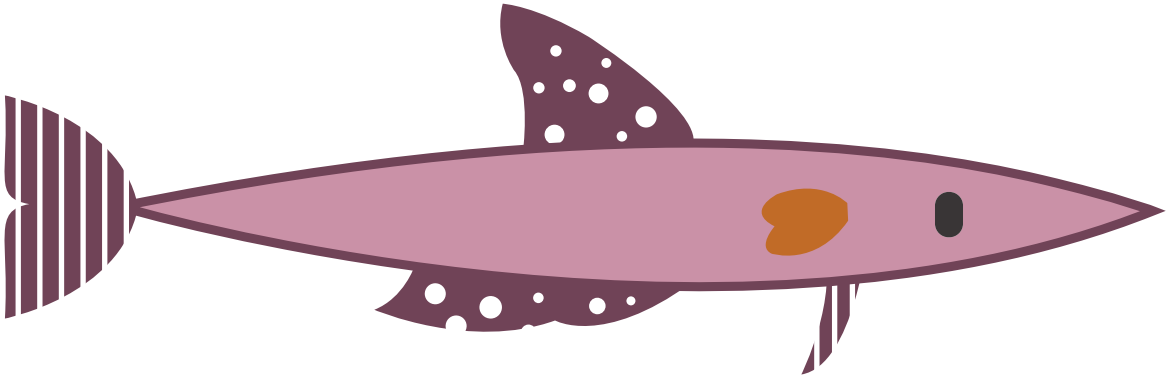

Estimated length in inches: _____ Length in inches: _____

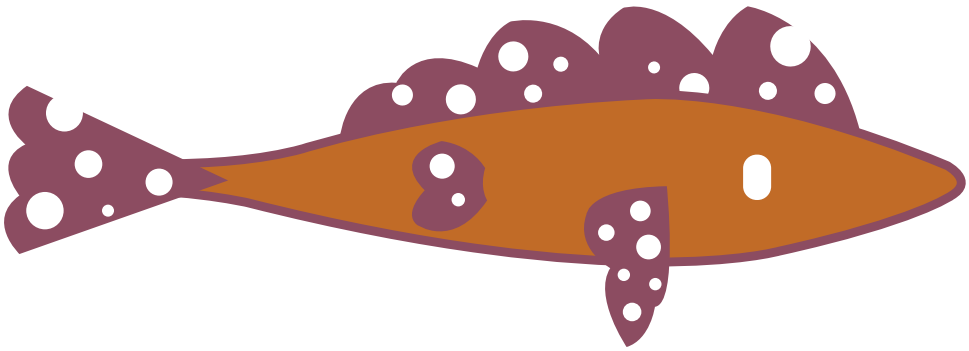

Estimated length in inches: _____ Length in inches: _____

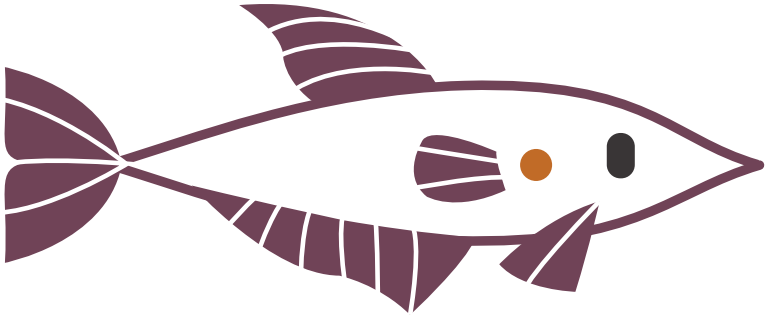

Estimated length in centimeters: _____ Length in centimeters: _____

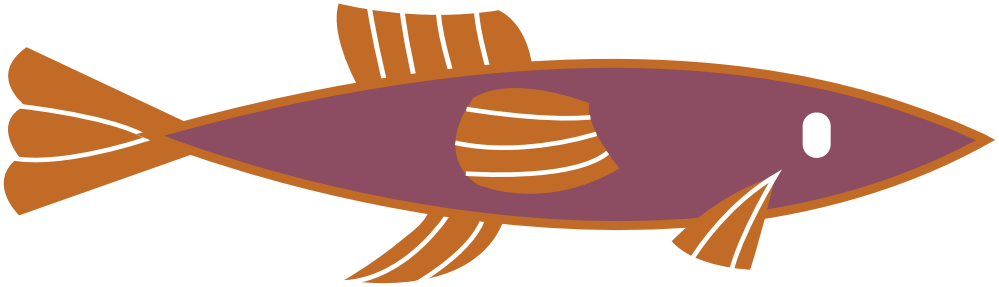

Estimated length in centimeters: _____ Length in centimeters: _____

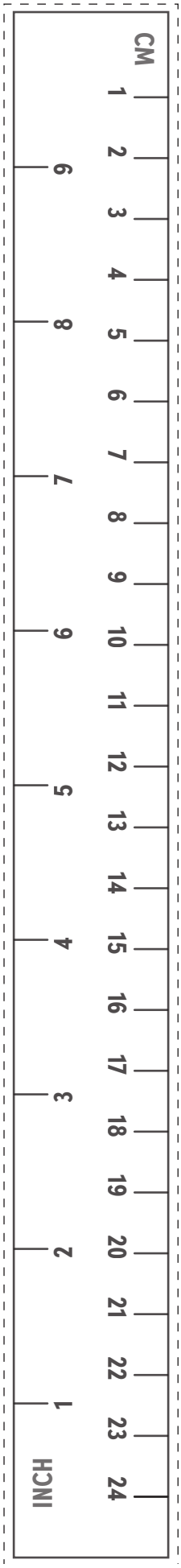

© 2007 - 2020 Education.com

Name _____ Date _____

Measurement Hunt

Directions: Search for five or more objects that are shorter than, about the same length as, and longer than one foot.

Shorter than one foot	About one foot	Longer than one foot
1.	1.	1.
2.	2.	2.
3.	3.	3.
4.	4.	4.
5.	5.	5.

© 2007 - 2020 Education.com

Mae Jemison Mini Book

To assemble the mini book:

1. Cut on the dotted lines.
2. Fold on solid lines.
3. Put pages in correct order.
4. Staple along left edge.

FOLD

1

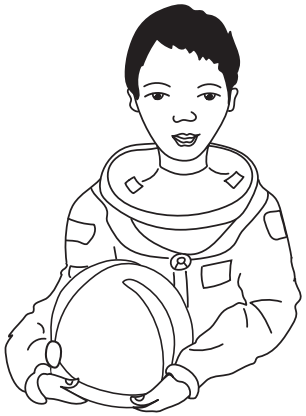

All About Mae Jemison

Colored by: _____

_____

3

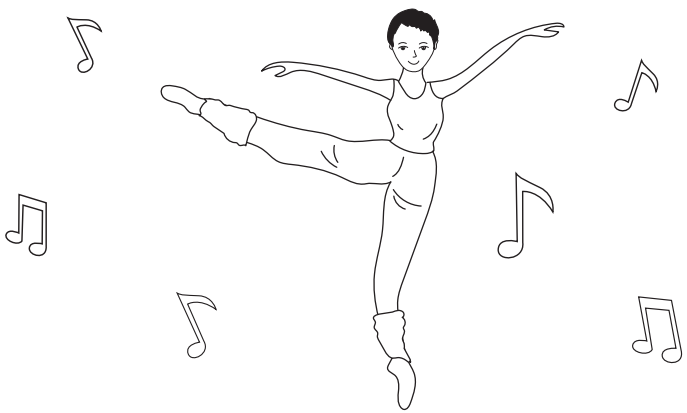

When she was little,
Mae liked to dance.

6

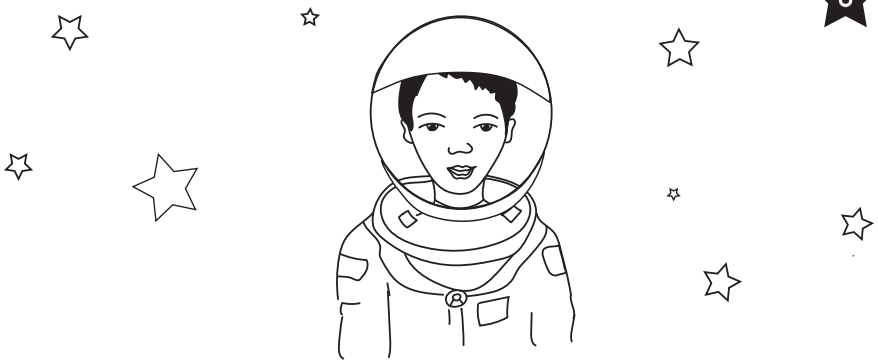

Mae was an astronaut.
She went to space.

8

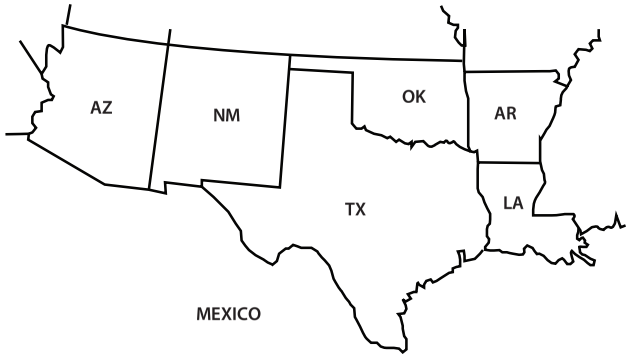

Mae now lives in Texas.
She still does research.

© 2007 - 2020 Education.com

Mae Jemison Mini Book

To assemble the mini book:

1. Cut on the dotted lines.
2. Fold on solid lines.
3. Put pages in correct order.
4. Staple along left edge.

2

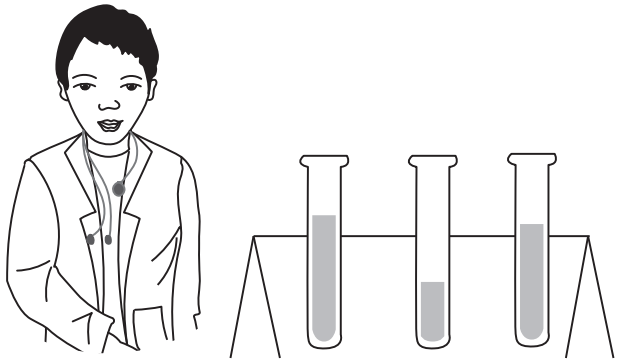

Mae is a scientist.
She is a researcher.

7

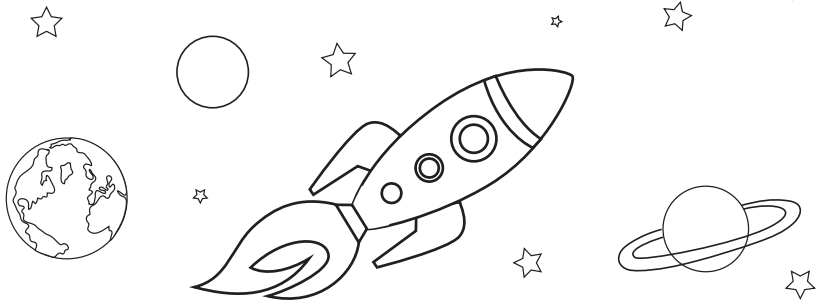

Mae was the first African American woman in space.

FOLD

4

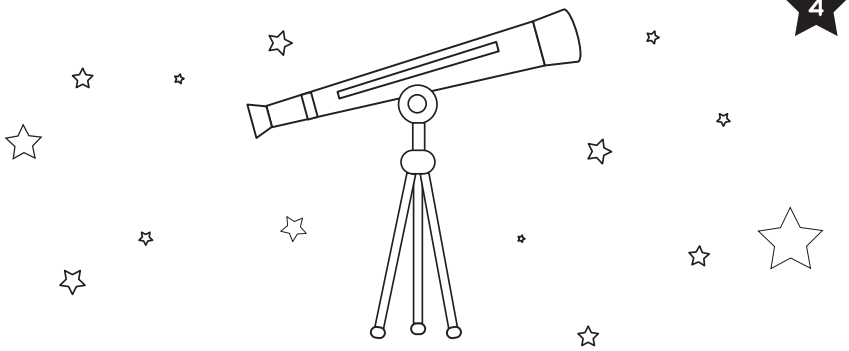

She liked astronomy.
She wanted to go to space.

5

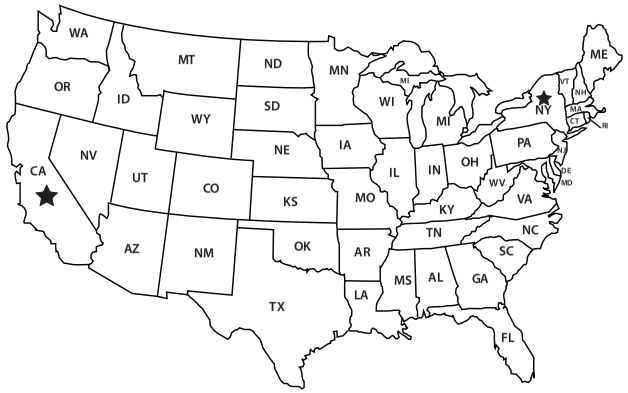

She went to school in California and New York.

© 2007 - 2020 Education.com

Day 3

Reading	Describe what is happening in each picture.
Writing	Reflect on a summer memory by drawing what happened at the beginning, middle, and end. Then write your short story on a separate sheet of paper.
Grammar	Sort the words based on the number of syllables.
Math	Circle the time shown on each clock. Write the time shown on each clock.
Fun Stuff	Find the weather terminology in the word search.

Picture Clues

Name: _____ **Date:** _____

Use the illustrations to describe what is happening in each picture. Color in the bubble next to the correct answer.

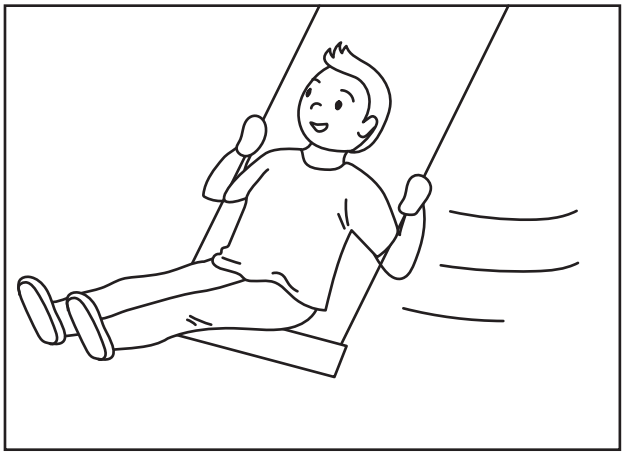

- ◯ The boy is running.
- ◯ The boy is swinging.
- ◯ The boy is crying.

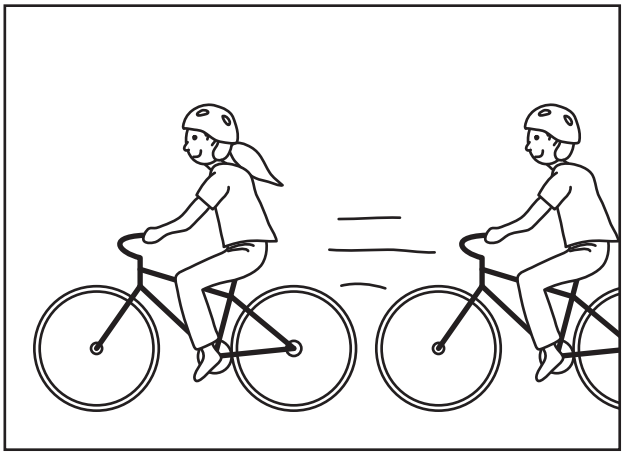

- ◯ The kids are swimming.
- ◯ The kids are sliding.
- ◯ The kids are biking.

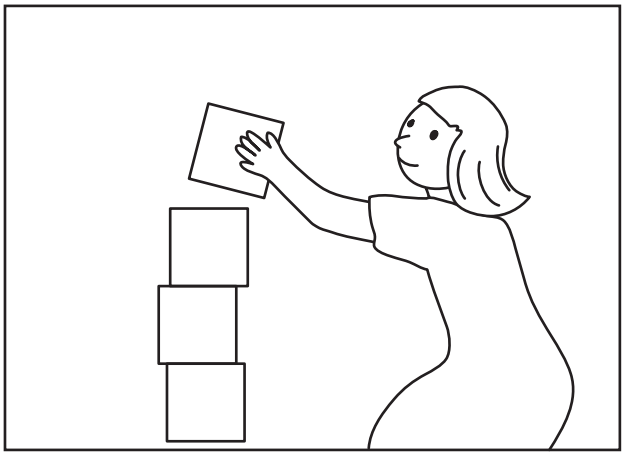

- ◯ The girl is building.
- ◯ The girl is running.
- ◯ The girl is dancing.

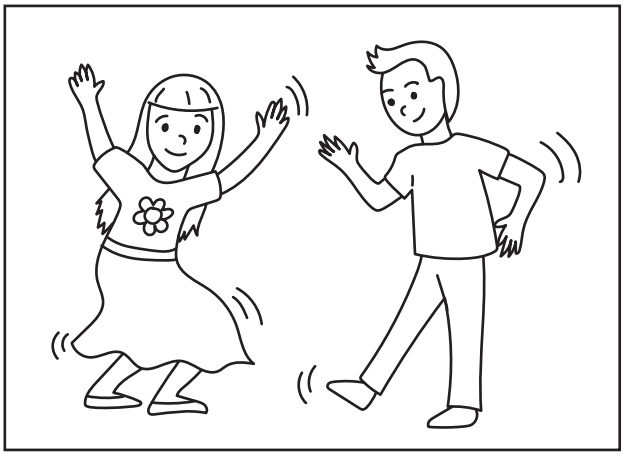

- ◯ The kids are dancing.
- ◯ The kids are driving.
- ◯ The kids are sleeping.

© 2007 - 2020 Education.com

Name _____ Date _____

Stretching Out Small Moments: Summer Stories

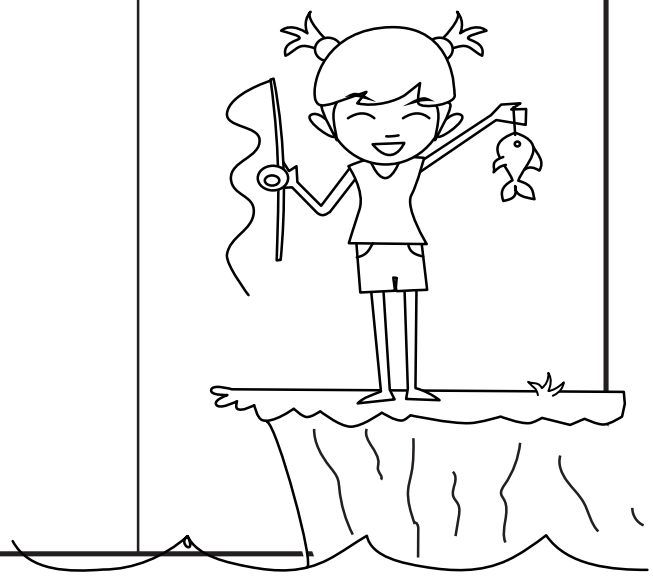

Think of a personal narrative you could write about something that has happened to you in the summer. Draw what would happen at the beginning, middle, and end of the story.

Beginning	Middle	End

Now put it all together! Get a separate piece of paper and write your story from beginning to end.

© 2007 - 2020 Education.com

Name: _____ Date: _____

Syllable Sort

Cut out the words below. Count how many syllables are in each word. Then paste them in the correct column.

One Syllable	Two Syllables	Three Syllables

Can	Begin	The
After	Why	Another
Make	Some	Old
	Number	

© 2007 - 2020 Education.com

Name _____ Date _____

Circle the Correct Time

The clocks are all showing different times. Which time listed below is correct?
Circle the correct answer.

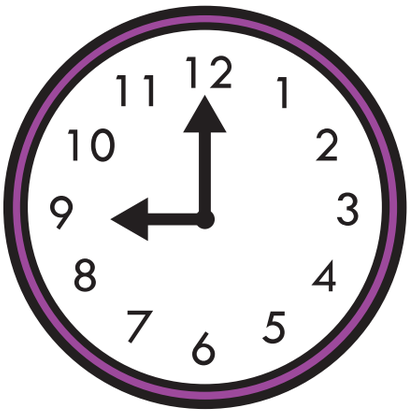

11:00 9:00

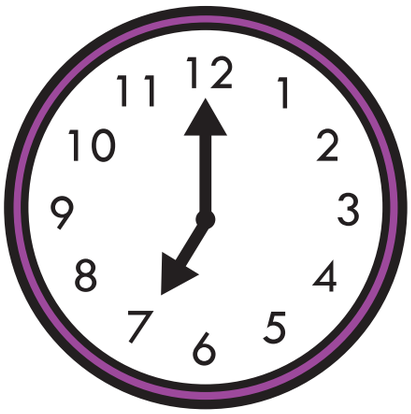

2:00 7:00

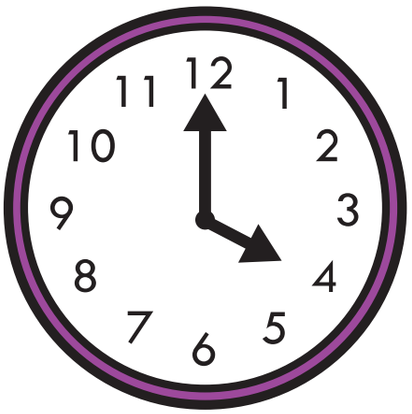

8:00 4:00

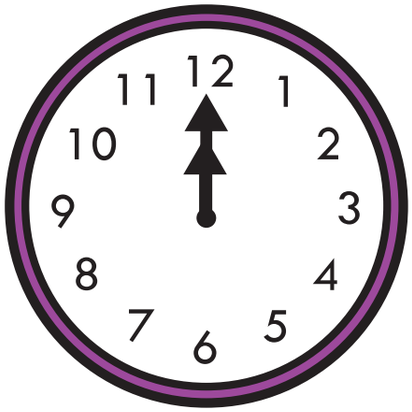

12:00 1:00

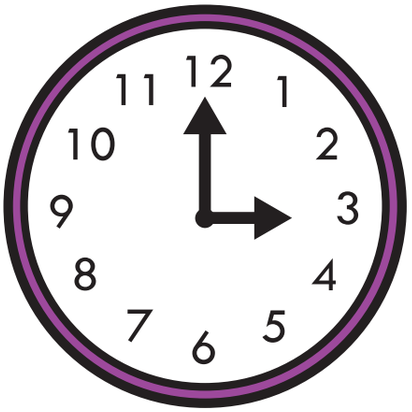

4:00 3:00

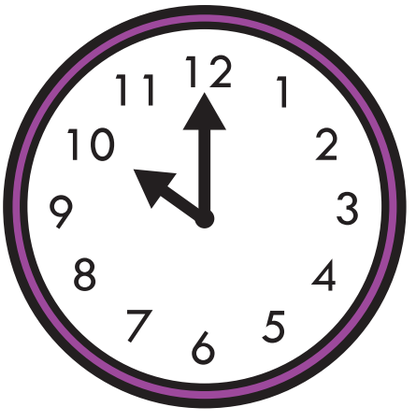

10:00 8:00

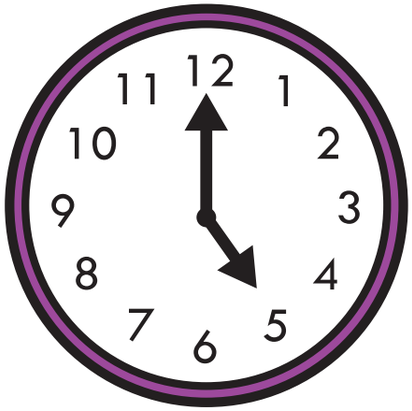

4:00 5:00

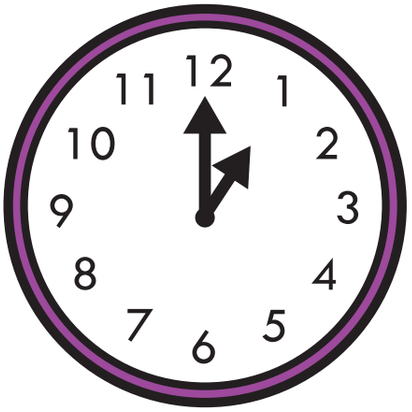

1:00 11:00

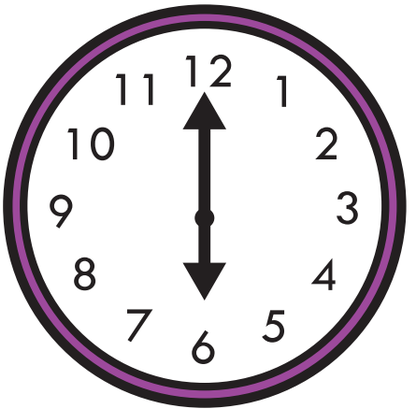

6:00 12:00

© 2007 - 2020 Education.com

Name: _____ Date: _____

On the Half Hour:

Telling Time with Clockwork Cat

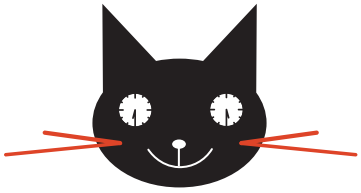

Directions: Write the time. The first problem has been done for you.

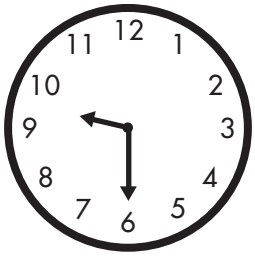

9:30

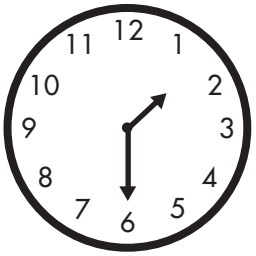

:

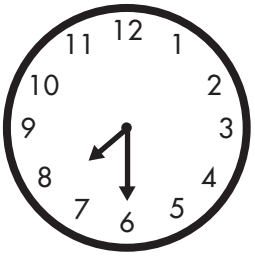

:

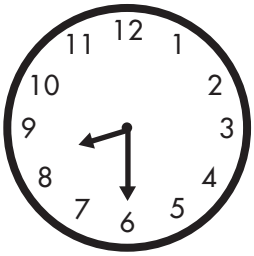

:

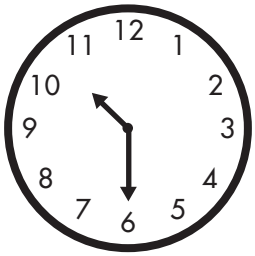

:

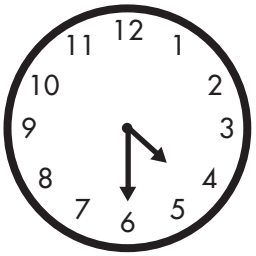

:

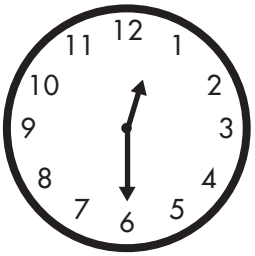

:

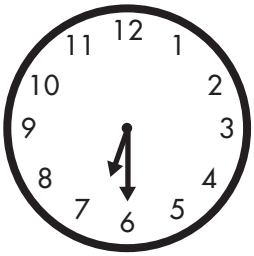

:

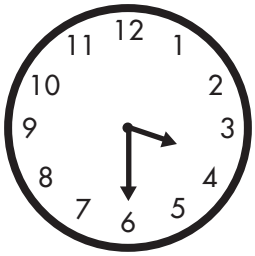

:

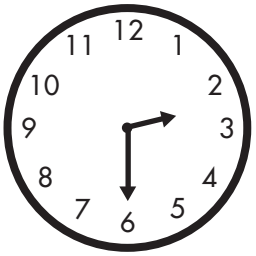

:

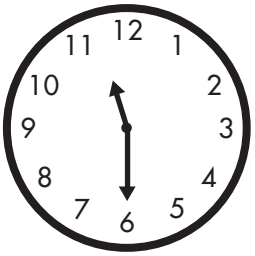

:

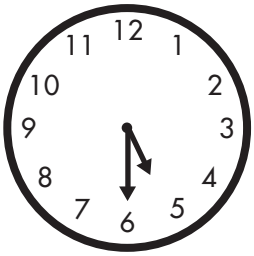

:

© 2007 - 2020 Education.com

Name _____ Date _____

Weather Terminology Word Search

A	Y	R	A	I	N	Y	W	H	Z	B	P	A	M	W
P	D	D	J	L	J	Q	A	U	T	A	U	I	R	D
M	N	P	M	C	N	Y	R	H	R	C	L	M	O	P
I	I	N	X	J	S	O	M	T	Y	D	O	Q	B	R
Y	W	S	G	X	D	W	L	U	L	G	D	L	E	E
K	B	H	K	L	D	Y	Q	V	X	T	G	D	D	Q
W	W	X	F	T	C	S	K	Z	V	O	U	O	J	K
Z	K	C	U	L	G	N	I	Z	E	E	R	F	F	F
R	T	Z	O	T	O	H	T	D	J	D	G	W	S	T
S	X	U	J	Q	W	G	F	P	S	V	J	X	P	Y
U	D	A	N	D	F	W	B	U	V	L	H	L	N	D
Y	B	Z	E	U	R	R	R	A	H	Z	G	N	Q	K
C	X	Z	S	I	W	I	H	F	X	K	U	P	Q	S
I	O	V	E	R	C	A	S	T	S	S	P	V	Q	Z
J	W	R	V	F	O	B	P	N	E	C	C	J	O	F

Word Bank:

foggy
overcast
cold
freezing
sunny
windy
warm
mild
rainy
partly cloudy
hot

© 2007 - 2020 Education.com

Day 4

Reading	Make inferences about each picture.
Writing	Draw and write about big events in your life. Then choose one moment and write your short story on a separate sheet of paper from beginning to end.
Grammar	Help Julie put the correct punctuation in her letter to Susie.
Math	Help the sushi chef complete the tally chart. Then answer the questions. Complete the picture graphs and answer the questions.
Fun Stuff	Learn about different goods and services.

Name _____ Date _____

Making Inferences

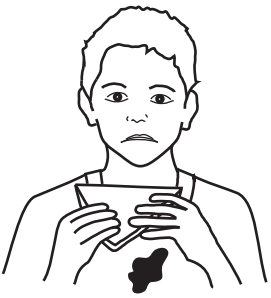

What is happening in the picture? Circle your guess.

The boy has finished eating his sandwich.

The sandwich stained the boy's shirt.

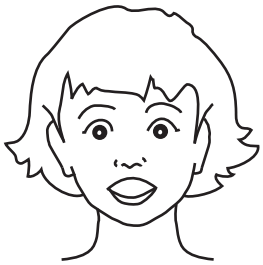

The girl is surprised.

The girl is sad.

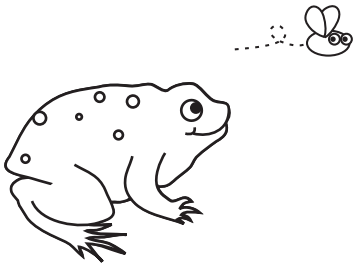

The frog is about to catch the fly.

The frog does not want to catch the fly.

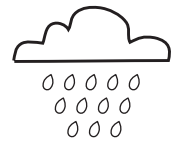

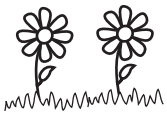

Rain helps the flowers grow.

The flowers will not grow.

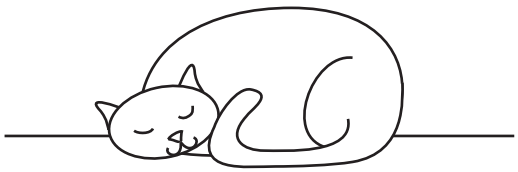

The cat is sleeping quietly.

The cat is having a bad dream.

© 2007 - 2020 Education.com

Name: _____ Date: _____

Story Brainstorm: Big Events

Think about what kind of big adventures you've had in your life. Think about births of siblings, moves, starting new schools, etc. Draw and write about four small moments below. Circle one moment you'd like to write a personal narrative about.

_____ _____	_____ _____
_____ _____	_____ _____

Now put it all together! Get a separate piece of paper and write your story from beginning to end.

© 2007 - 2020 Education.com

Name _____ Date _____

WRITING: GRAMMAR & PUNCTUATION

Summer Camp

Fill in the blanks. Use a period, comma, exclamation point, or question mark. In some cases, more than one type of mark can be correct.

Dear Susie___

Hi___ How are you___ I'm having a great time at camp___ Everyday I ride horses___ play volleyball___ and sit around the campfire___ I've made many new friends___

How is your summer___ I can't wait to see you in the fall___

Your friend___

Julie

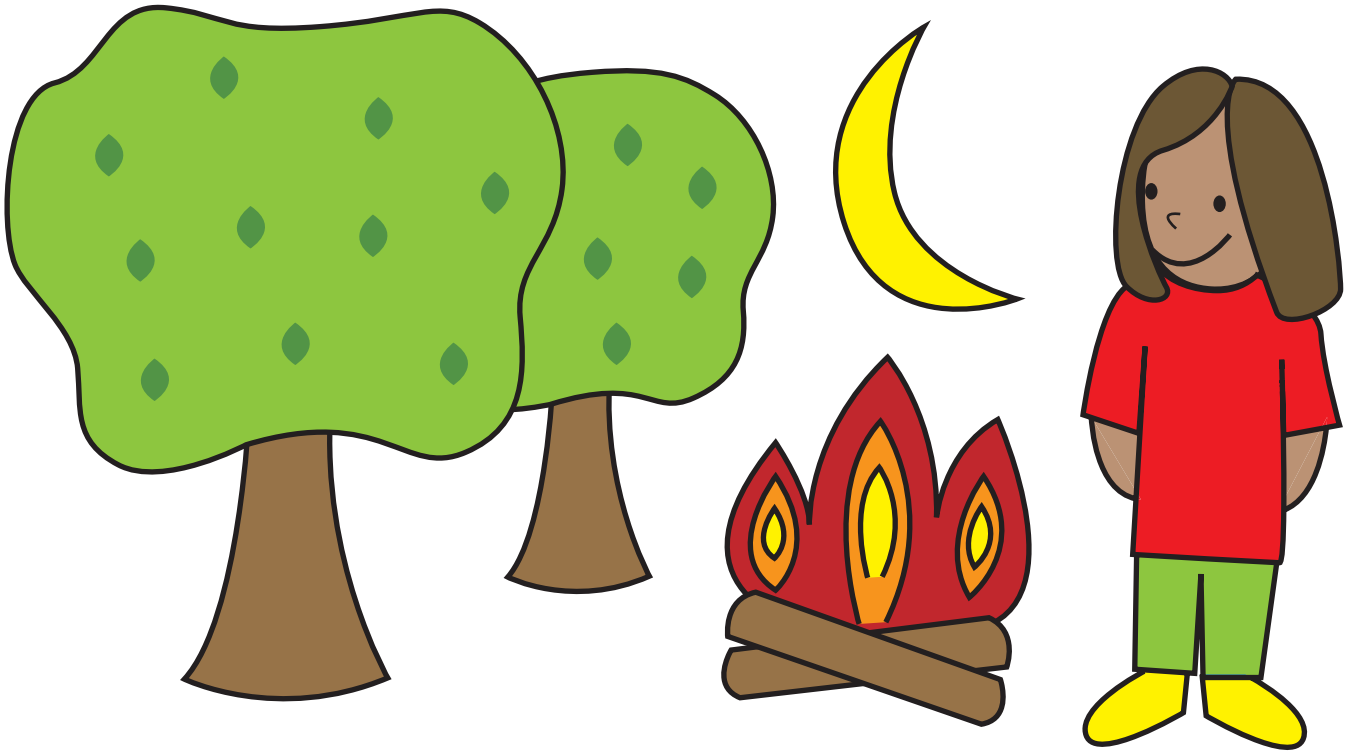

© 2007 - 2020 Education.com

Name _____ Date _____

Sushi Chef

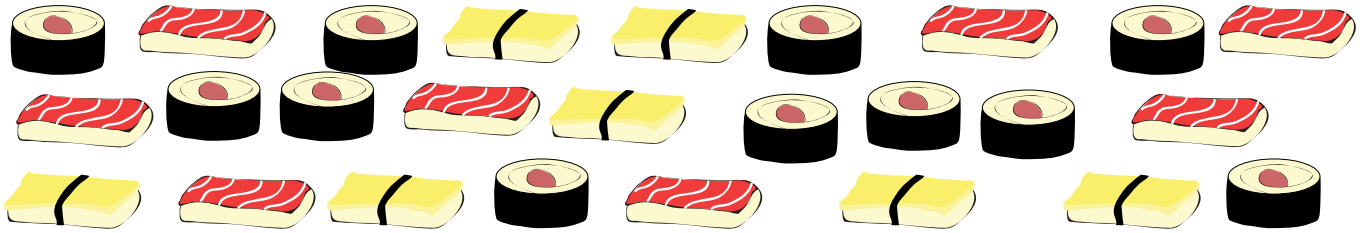

Help the sushi chef record how much sushi he sold in the table below. First count how many of each type of sushi you see below and mark it in the table. Then write it in number form. Finally, answer the questions.

Type of sushi	Tally marks	Number
Tuna roll		
Salmon sushi		
Egg sushi		

1. Which type of sushi was the most popular?

_____

_____

2. Which type of sushi was the least popular?

_____

_____

3. How many more tuna rolls did the chef sell than egg sushi?

_____

_____

© 2007 - 2020 Education.com

Name _____

Date _____

Make a Picture Graph
At the Bakery

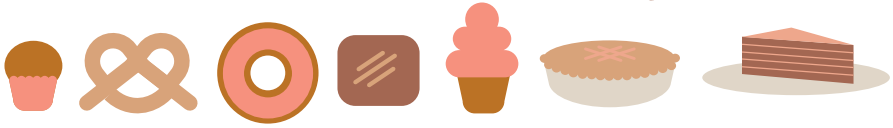

Complete each picture graph. Then answer each question.

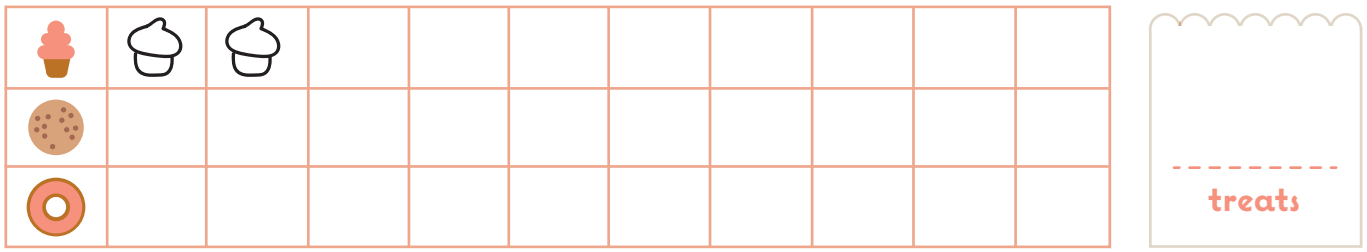

Tommy bought 2 cupcakes, 1 cookie, and 3 doughnuts. How many treats did he buy altogether?

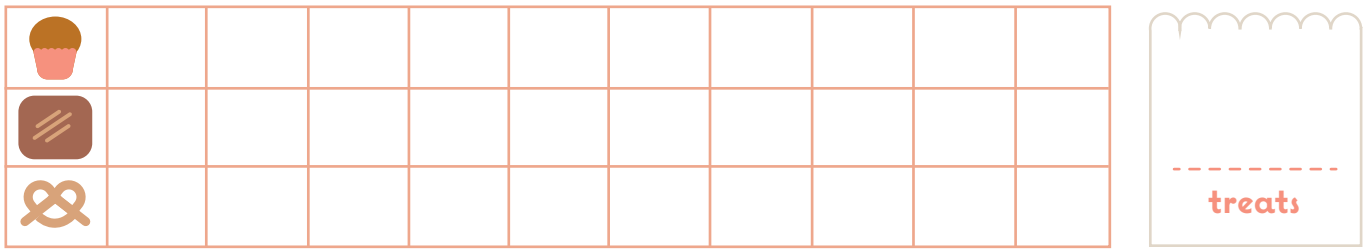

Jamie bought 5 muffins, 3 brownies, and 2 pretzels. How many treats did Jamie buy altogether?

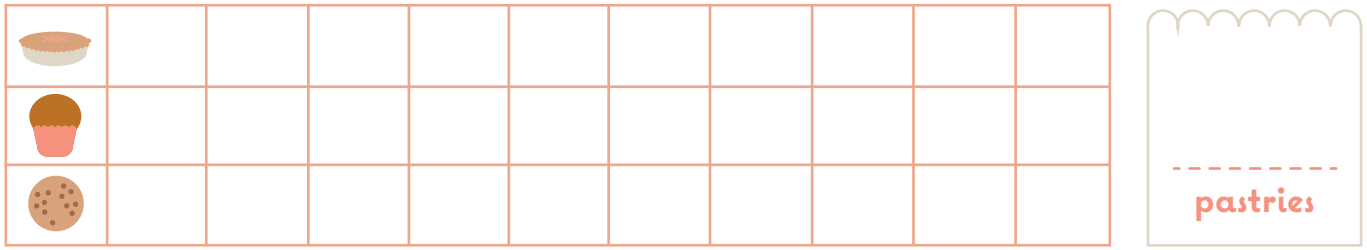

Abi wants to buy 1 pie, 4 muffins, and 2 cookies. How many pastries are there altogether?

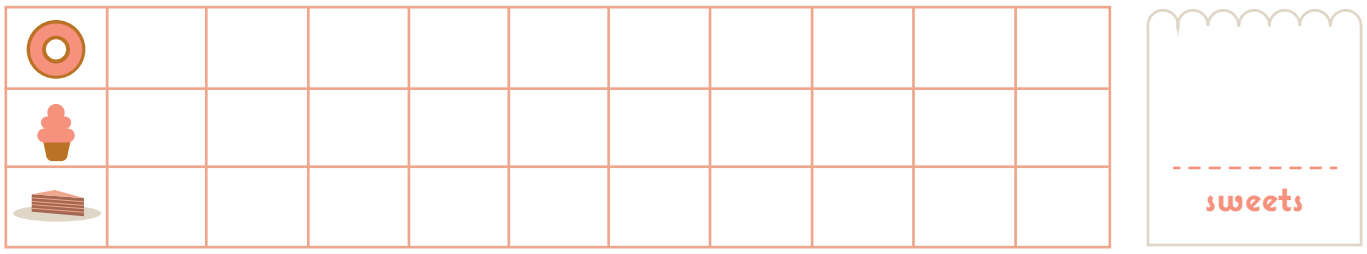

There are 5 doughnuts, 1 cupcake, and 1 piece of cake. How many sweets are altogether?

© 2007 - 2020 Education.com

Name _____ Date _____

Goods or Service?

A service is something someone does for you. Goods are things that you buy.
Write "s" in the box if a person provides a service.
Write "g" in the box if a person makes or sells a good.

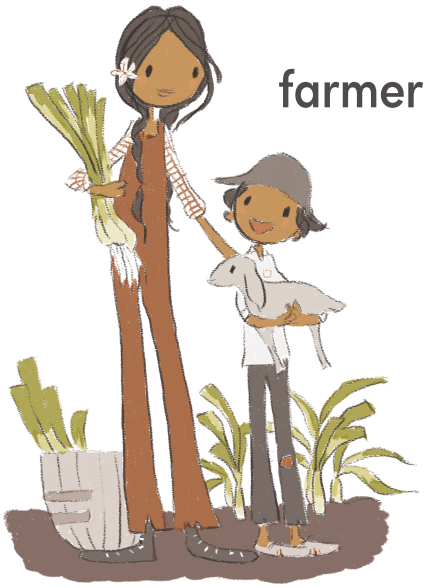

farmer ☐

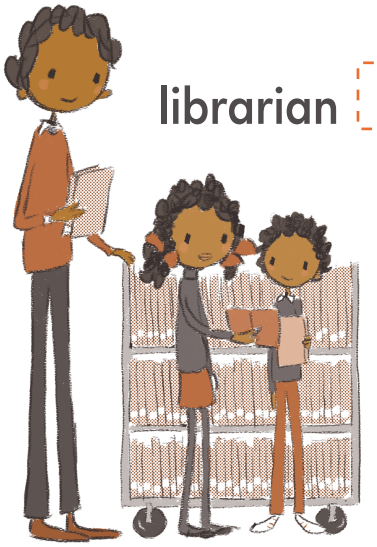

librarian ☐

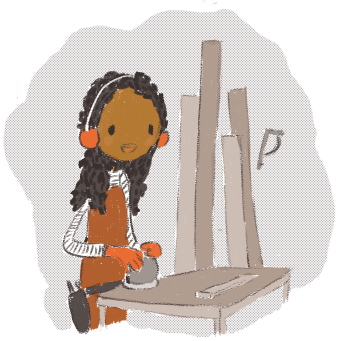

woodworker ☐

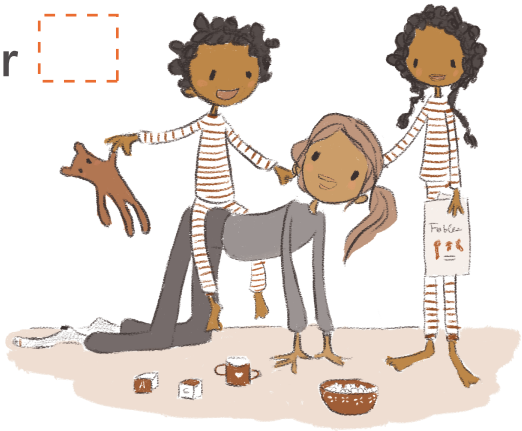

babysitter ☐

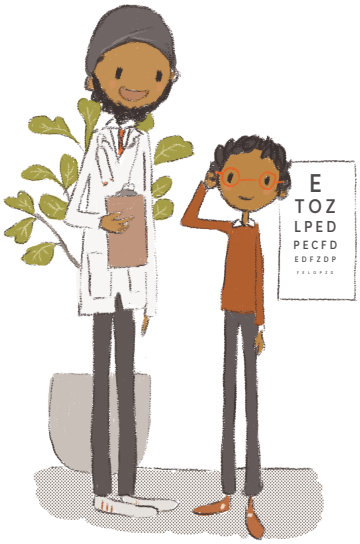

doctor ☐

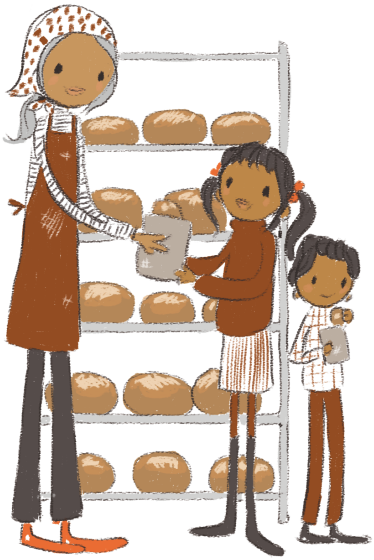

baker ☐

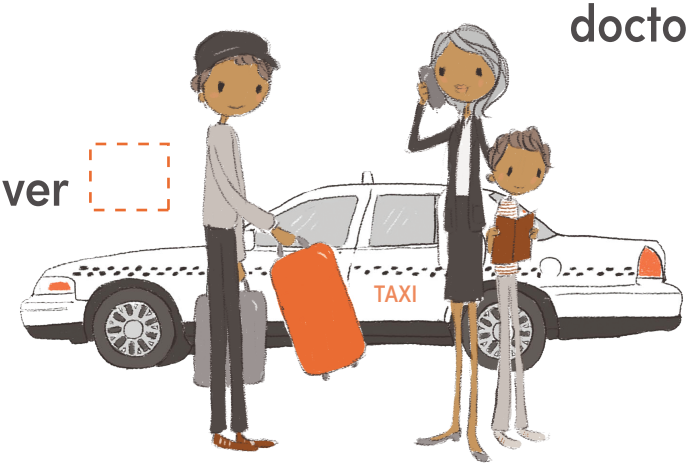

taxi driver ☐

© 2007 - 2020 Education.com

Day 5

Reading	Decide whether each text is fiction or nonfiction.
Writing	Write a story about your family.
Grammar	Draw lines to match the opposite words.
Math	Use the bar graph about favorite sports to answer each question. Create a bar graph about picnic spots.
Fun Stuff	Circle the animals that can be found in the desert.

Name _____ Date _____

Which Is It?

Decide whether each text is fiction or nonfiction.
Cut them out and glue them on the correct page.

FICTION	NONFICTION

a paragraph about what horses eat

a book about the water cycle

a tale about a spider and a fly who are friends

a story about a girl who gets super powers

© 2007 - 2020 Education.com

Name _____ Date _____

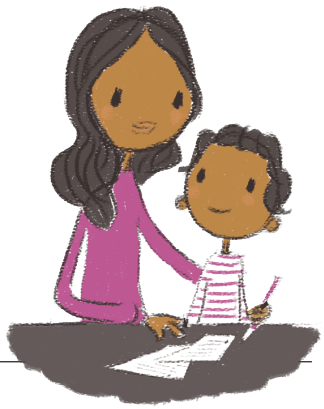

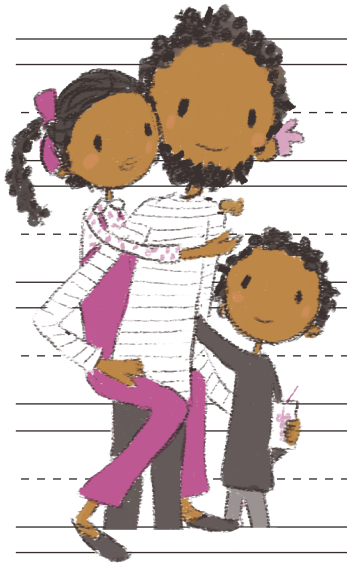

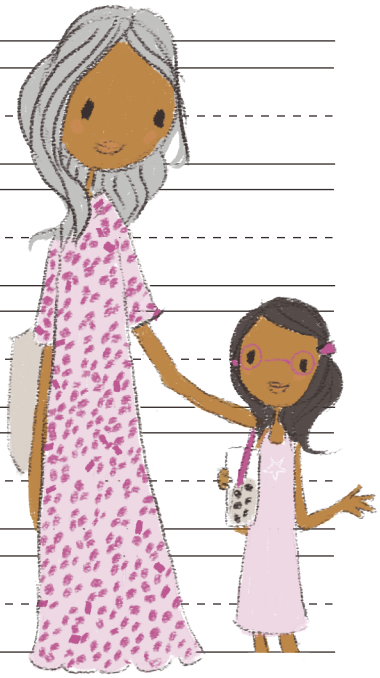

STORY STARTERS

Write About Your Family

Write a story about your family.

© 2007 - 2020 Education.com

Name: _____ Date: _____

It's the Opposite

Draw lines to match the opposite words.

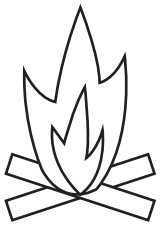

Hot

Big

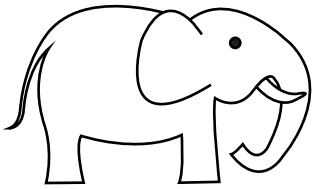

Tall

Fast

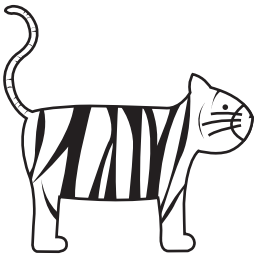

Soft

High

Short

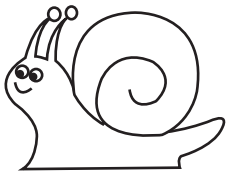

Slow

Hard

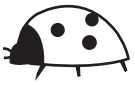

Low

Small

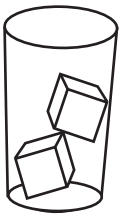

Cold

Now pick a pair of opposite words.
Write sentences using the words below.

_____

_____

_____

_____

_____

_____

© 2007 - 2020 Education.com

Name: _____

Date: _____

BEGINNING BAR GRAPHS:

Favorite Sports

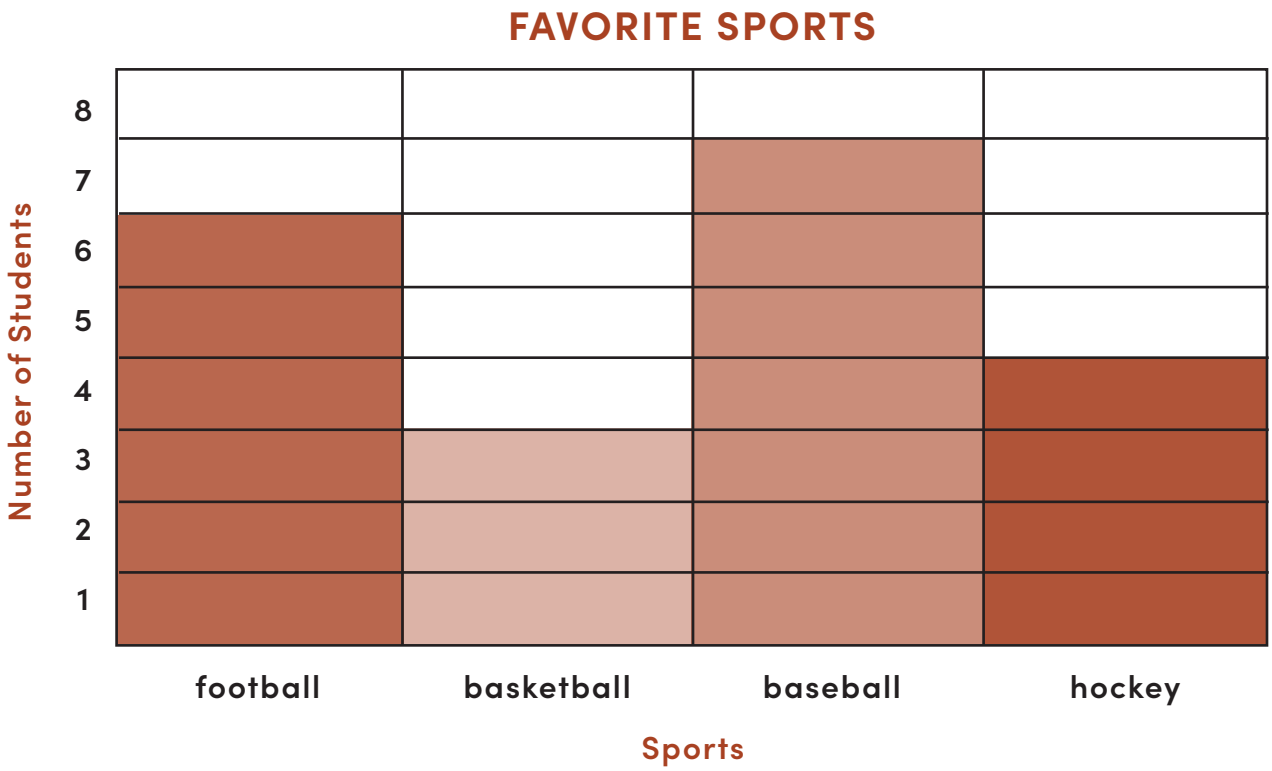

Use the bar graph to answer the questions.

1. How many students like football? _____

2. How many students like baseball? _____

3. How many students like basketball? _____

4. How many students like hockey? _____

© 2007 - 2020 Education.com

Name _____

Date _____

Create a Bar Graph: Favorite Picnic Spots

Based on the information given, fill out the table.

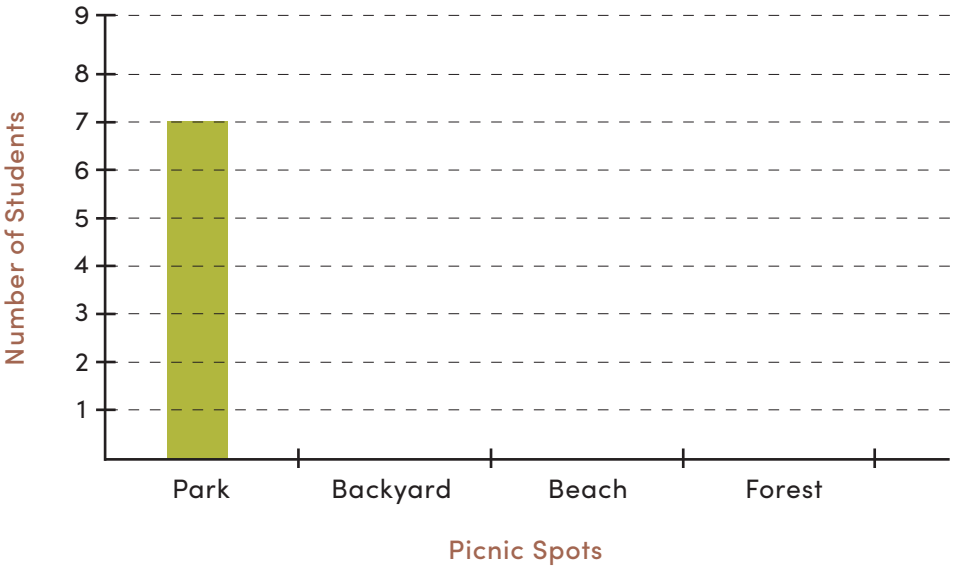

Then complete the bar chart and answer the questions.

A group of students were asked what their favorite picnic spots are:

Park ~~||||~~ ||

Backyard ~~||||~~ |||

Beach ~~||||~~ |

Forest ||||

Picnic Spots	Students
Park	7
Backyard	
Beach	
Forest	

What is the most popular picnic spot? _____

Which picnic spot is the least popular? _____

© 2007 - 2020 Education.com

Who Belongs in the Desert?

Name_____

Date_____

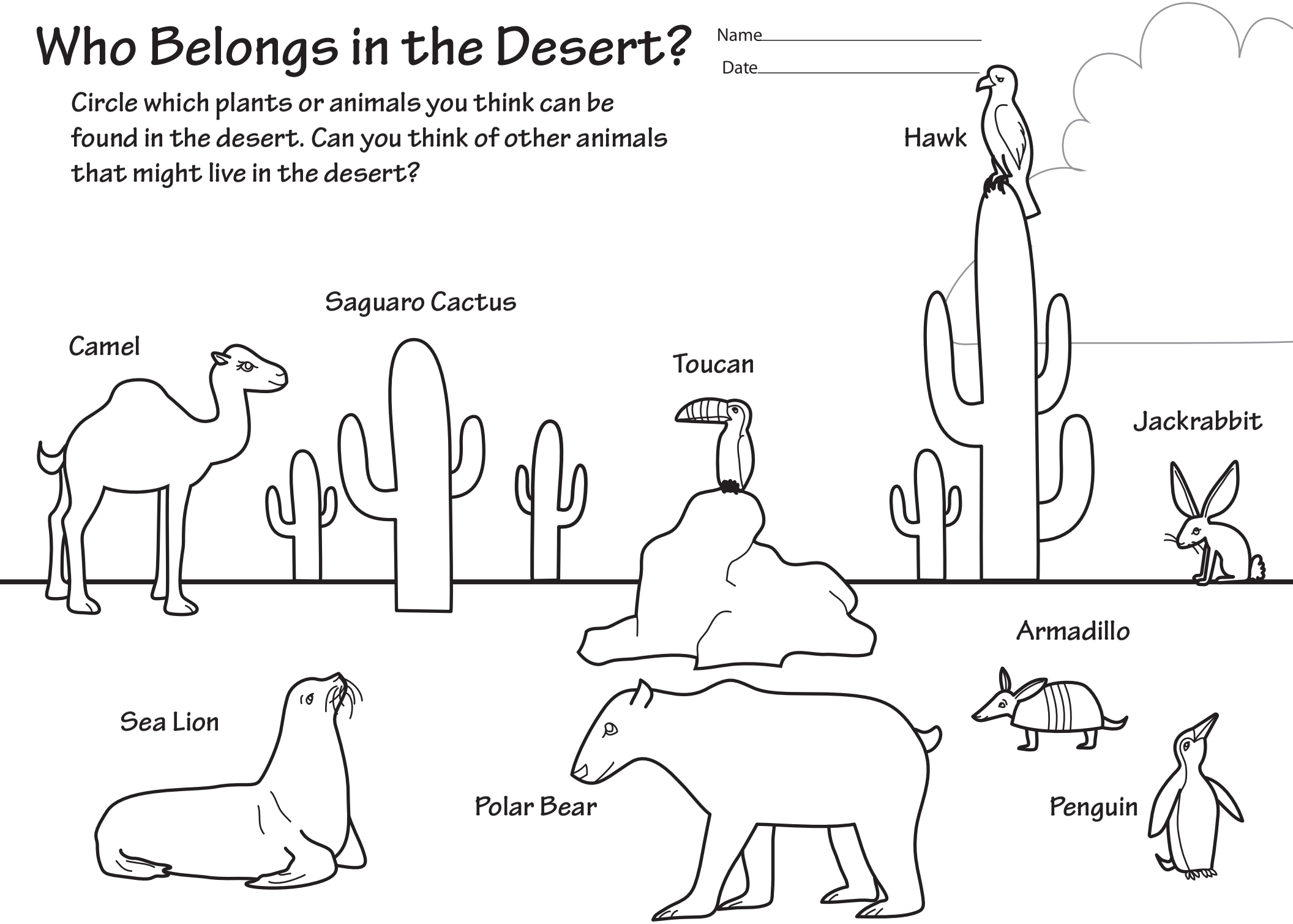

Circle which plants or animals you think can be found in the desert. Can you think of other animals that might live in the desert?

Education.com

Find worksheets, games, lessons & more at education.com/resources

© 2007 - 2020 Education.com

Week 3

Fall Review Packet

Answer Keys

2nd Grade

Use these answer keys to check your work!

Education.com

Name _____ Date _____

ANSWERS

CAUSE & EFFECT

A cause is the reason why something happens. An effect is what happens.

Cause		Effect
Because Rachel studied,	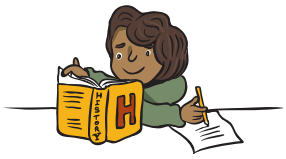	she got an A on her test.

Circle the best way to end each sentence.

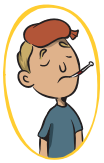

Kevin has a fever

- because he caught a virus.
- because he stayed home yesterday.

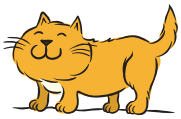

The cat is happy

- because she is going to eat.
- because she is going to the doctor.

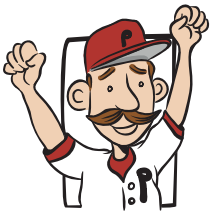

Because the team won the game,

- the fan was hungry.
- the fan was happy.

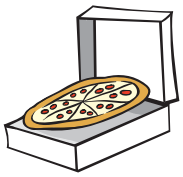

The family ordered a large pizza

- because they forgot to make dinner.
- because they were full.

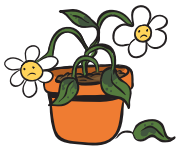

Because the flowers were not watered,

- they were strong and healthy.
- they were dry and weak.

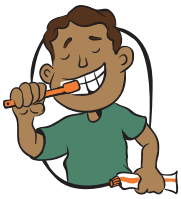

Because Joe always brushed his teeth,

- he had to see the dentist often.
- he never had a cavity.

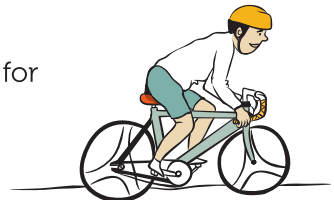

The man went for a bike ride

- because the weather was good.
- because he was tired.

© 2007 - 2020 Education.com

Where Are My Sight Words?

Name _____ Date _____

Find and circle all the words from the word list below. Answer key

E	K	B	G	E	T	Y	E	S
O	W	E	B	I	G	E	J	H
T	E	F	K	W	U	L	U	E
W	N	O	E	O	B	L	M	A
O	T	R	E	R	E	O	P	A
N	S	E	G	K	E	W	A	A
E	I	S	I	W	N	O	N	T
E	X	S	R	O	T	O	O	W
E	E	N	L	E	E	L	A	O

Word List

big	one	work	get
yellow	jump	too	been
two	girl	she	went
six	before	on	yes

© 2007 - 2020 Education.com

Name _____ **How Long?** Date _____ ANSWER KEY

You can use s to measure.

This pencil is 4 s long.

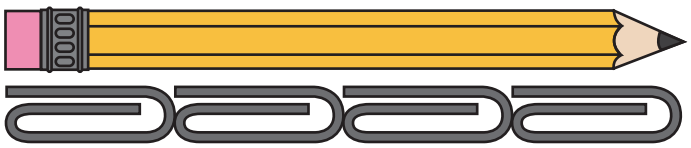

Use a real to measure each picture.

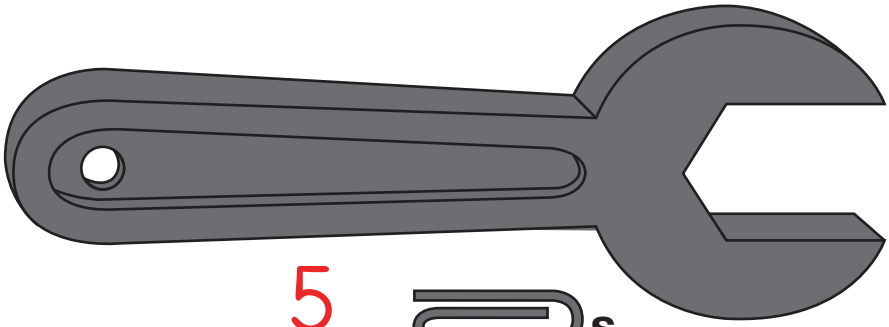

5 s

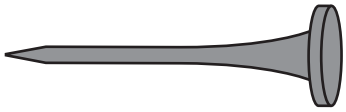

2 s

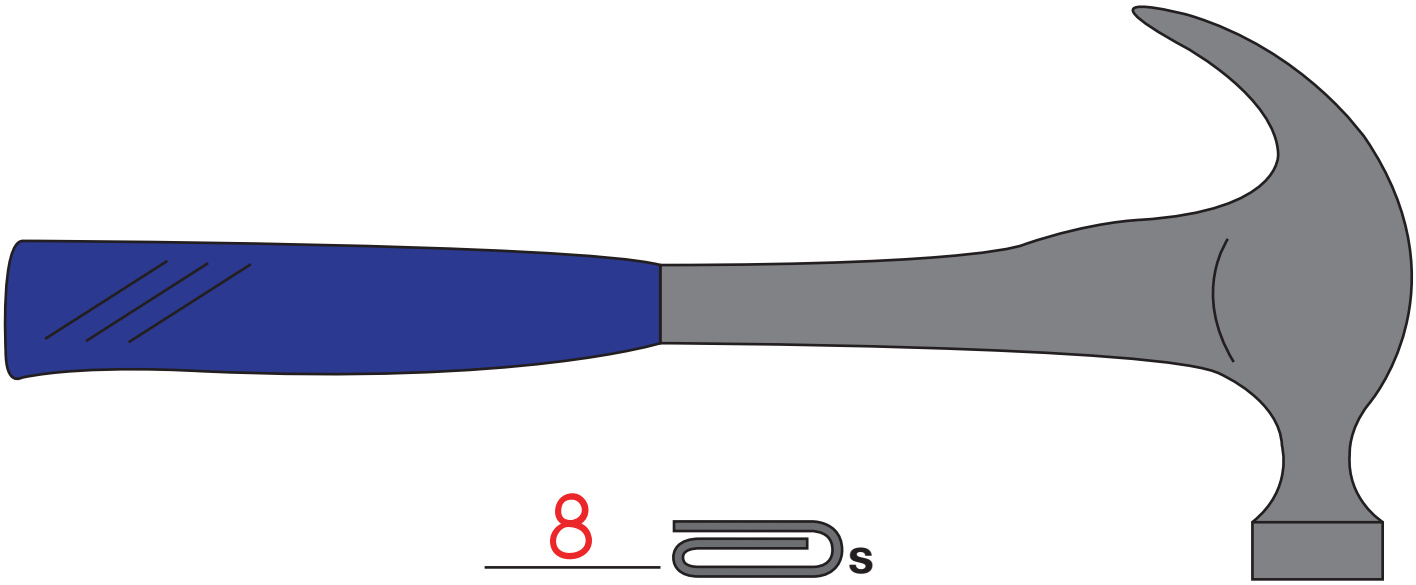

8 s

Find these objects around your house. Use your s to measure them!

Answers may vary

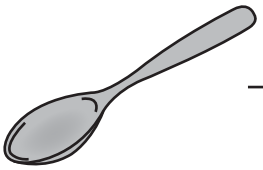

_____ s

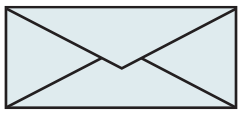

_____ s

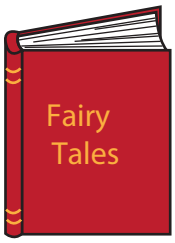

_____ s

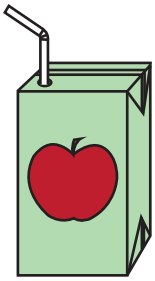

_____ s

© 2007 - 2020 Education.com

Name _____ Date _____

Answer Key

Determining Relative Length:

Shortest to Longest

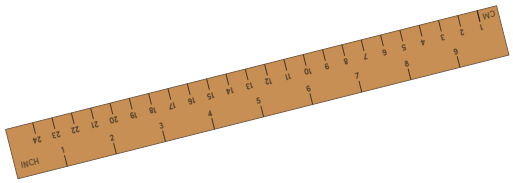

Number each set of three items from 1 to 3, 1 being the shortest and 3 being the longest. Write the numbers in the boxes below each item.

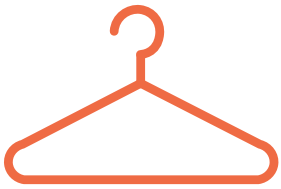

Hanger

2

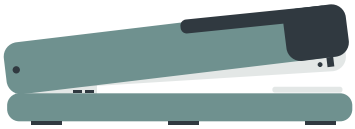

Stapler

1

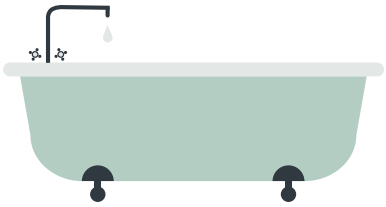

Bathtub

3

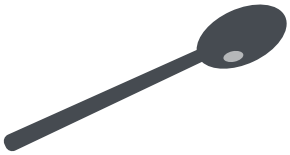

Spoon

1

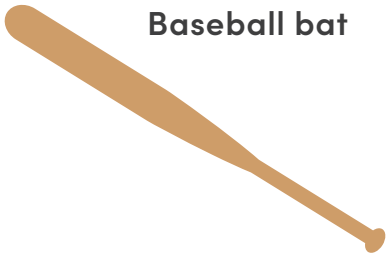

Baseball bat

3

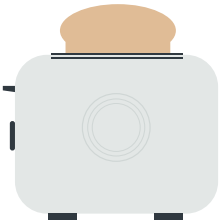

Toaster

2

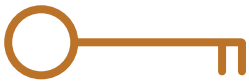

Key

1

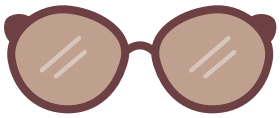

Sunglasses

2

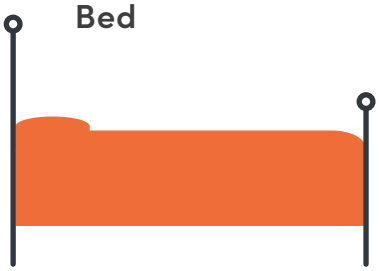

Bed

3

© 2007 - 2020 Education.com

Answers

Name: _____ Date: _____

Main Idea: Farmers

Read each sentence. Cut the sentences out and decide which sentence is the main idea and which are the supporting details. Glue the sentences in order in the boxes provided.

Main Idea:

Farmers grow vegetables that people buy and eat.

Supporting Detail 1

Farmers plant vegetable seeds in the fields.

Supporting Detail 2

Farmers harvest the vegetables.

Supporting Detail 3

People buy the vegetables and eat them.

Farmers plant vegetable seeds in the fields.

People buy the vegetables and eat them.

Farmers grow vegetables that people buy and eat.

Farmers harvest the vegetables.

© 2007 - 2020 Education.com

Name _____ Date _____

Answer Key

Digraphs: Wh, Sh, Ch, and Th

Digraphs are two letters that make one sound when joined together. Some examples are wh, sh, ch, and th.

Directions: Say the word in the left box. Use the picture to help you. Then, read the words in the right box. Circle the word that has the same digraph sound as the word on the left.

wheel	clown	whistle	hat
shelf	spin	dog	wish
cheese	hand	sun	chair
thumb	pie	flute	thorn
sheep	bone	ship	kite
whale	nose	cook	where
chicken	chalk	book	bag
that	mat	up	thanks
shadow	beet	shower	doll
change	pig	hike	cherry

© 2007 - 2020 Education.com

Name _____ Date _____

Measure the Fish!

Be sure to print at 100%.

Estimate the length of each fish. Then cut out the ruler to measure each fish in inches or centimeters.

Answer Key

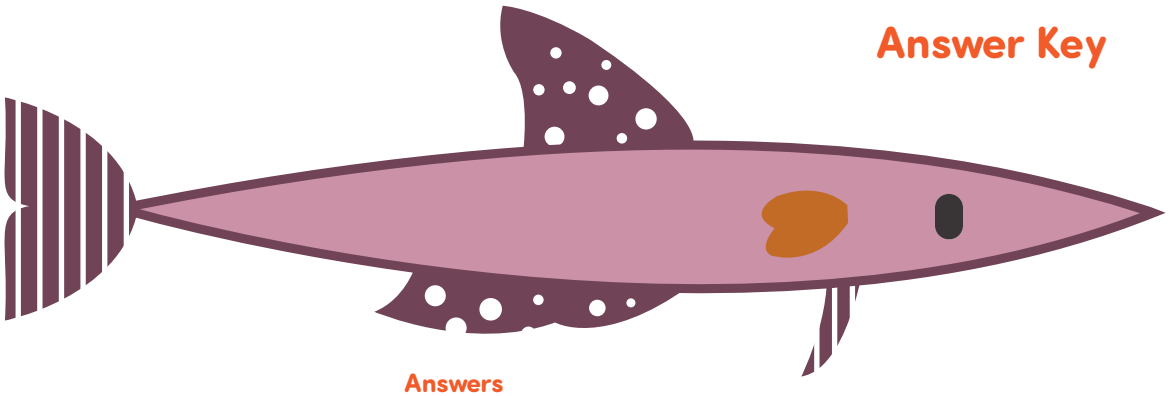

Estimated length in inches: Answers may vary. Length in inches: 6 in.

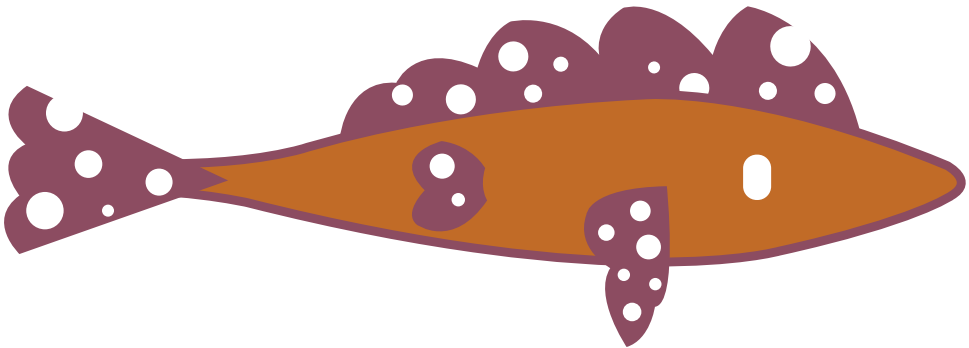

Estimated length in inches: Answers may vary. Length in inches: 5 in.

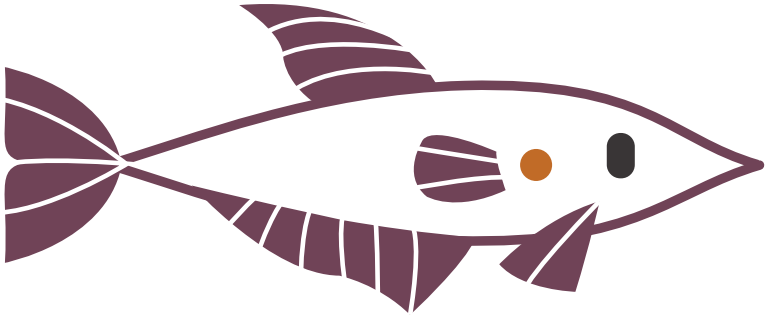

Estimated length in centimeters: Answers may vary. Length in centimeters: 10 cm.

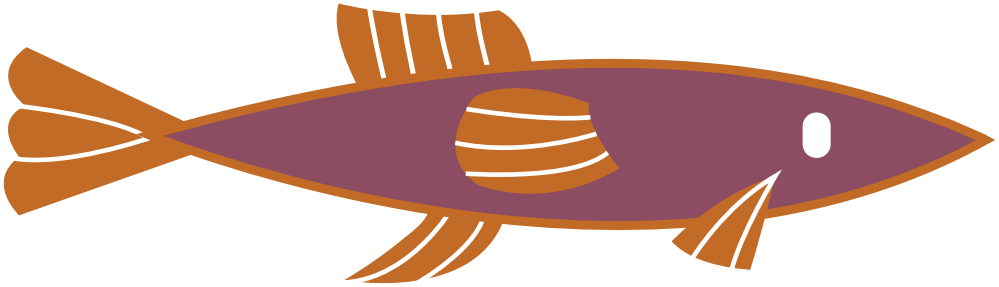

Estimated length in centimeters: Answers may vary. Length in centimeters: 13 cm.

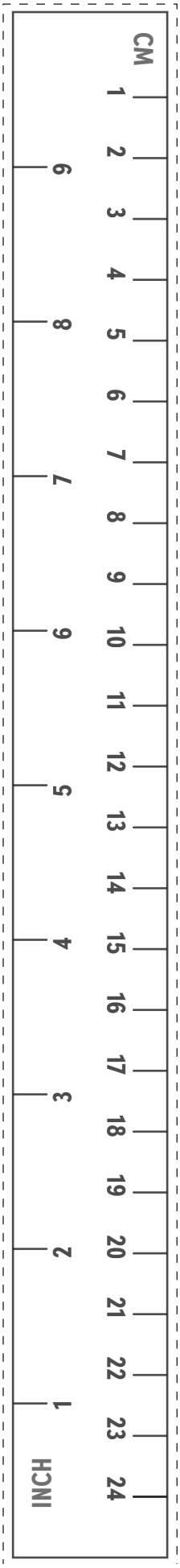

© 2007 - 2020 Education.com

Answers

Picture Clues

Name: _____ **Date:** _____

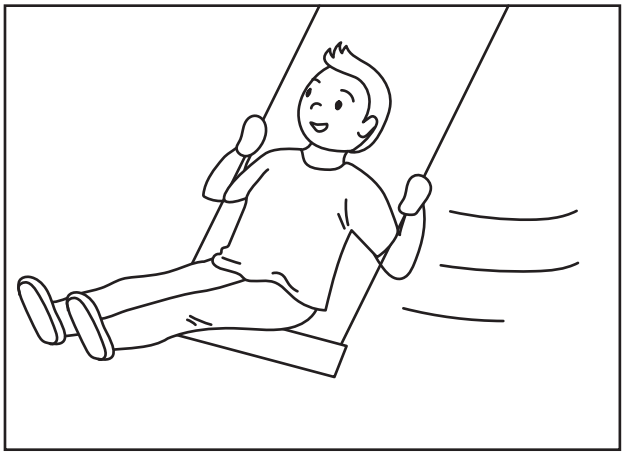

Use the illustrations to describe what is happening in each picture. Color in the bubble next to the correct answer.

- ○ The boy is running.
- ● The boy is swinging.
- ○ The boy is crying.

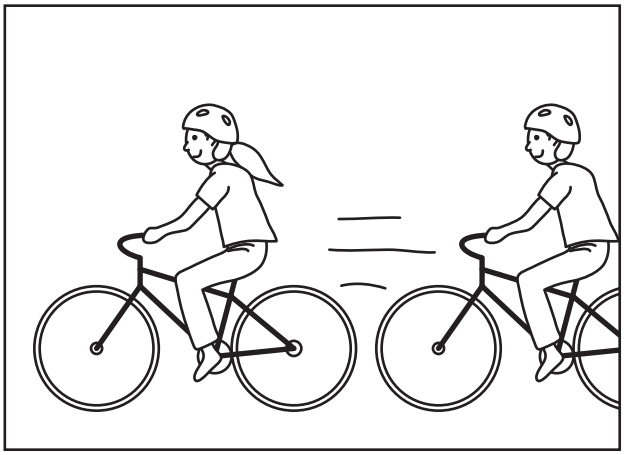

- ○ The kids are swimming.
- ○ The kids are sliding.
- ● The kids are biking.

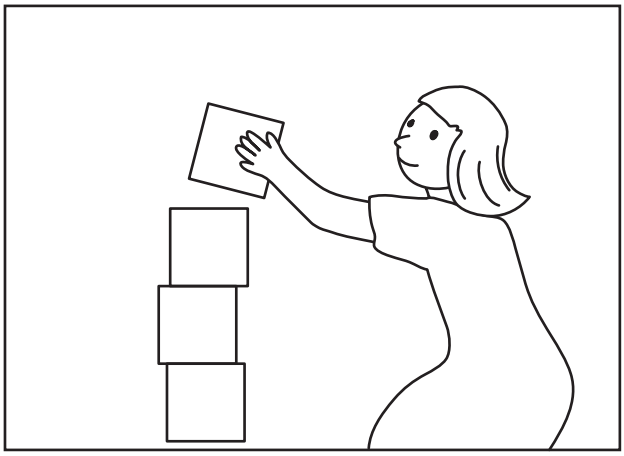

- ● The girl is building.
- ○ The girl is running.
- ○ The girl is dancing.

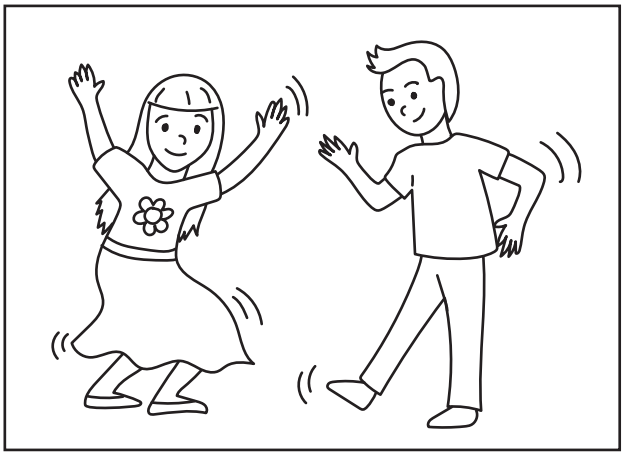

- ● The kids are dancing.
- ○ The kids are driving.
- ○ The kids are sleeping.

© 2007 - 2020 Education.com

Name: _____ Date: _____

ANSWERS

Syllable Sort

Cut out the words below. Count how many syllables are in each word. Then paste them in the correct column.

One Syllable	Two Syllables	Three Syllables
Can	Begin	Another
The	Number	
Why	After	
Make		
Old		
Some		

Can	Begin	The
After	Why	Another
Make	Some	Old
	Number	

© 2007 - 2020 Education.com

Name _____ Date _____

Circle the Correct Time

The clocks are all showing different times. Which time listed below is correct?
Circle the correct answer.

ANSWER KEY

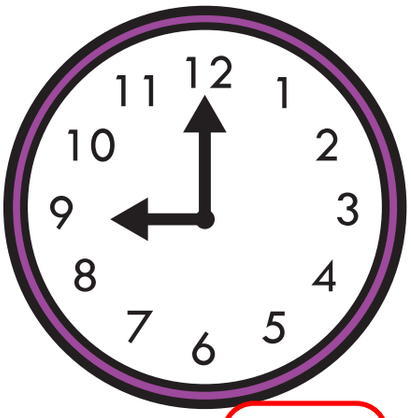

11:00 **9:00**

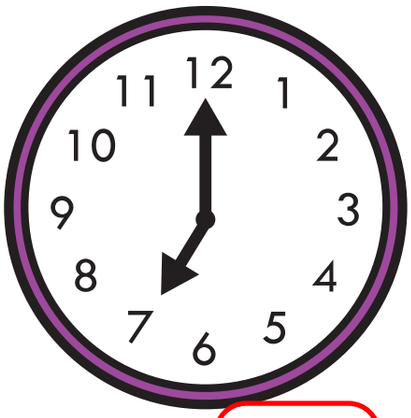

2:00 **7:00**

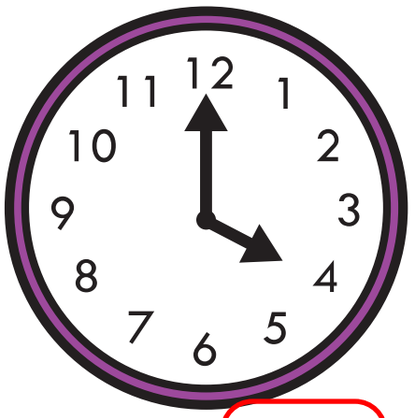

8:00 **4:00**

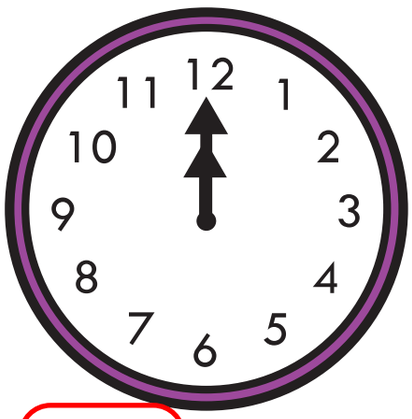

12:00 1:00

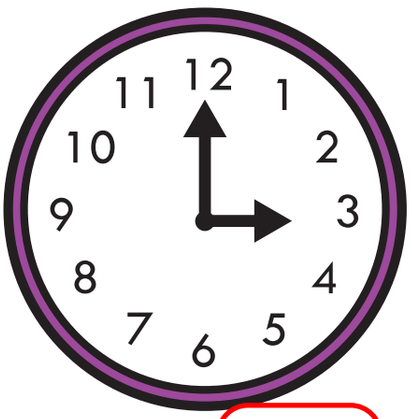

4:00 **3:00**

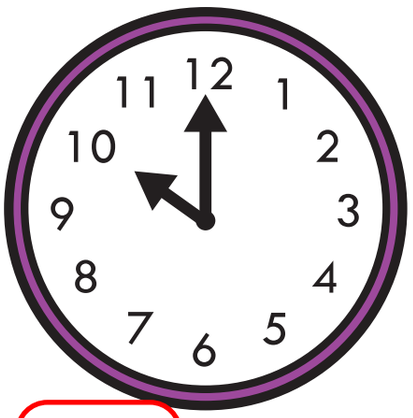

10:00 8:00

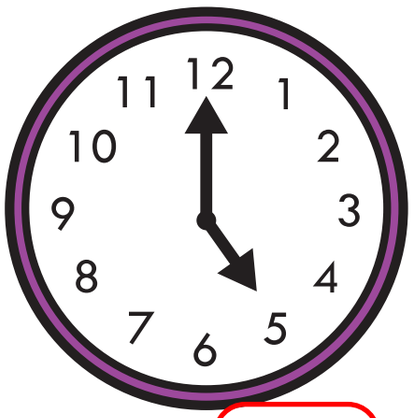

4:00 **5:00**

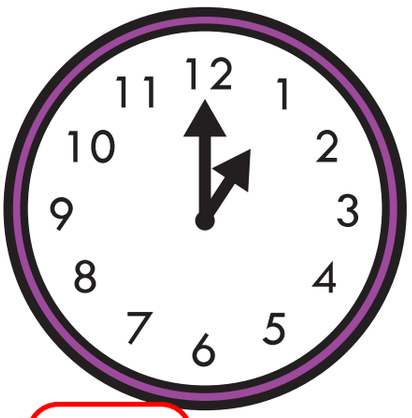

1:00 11:00

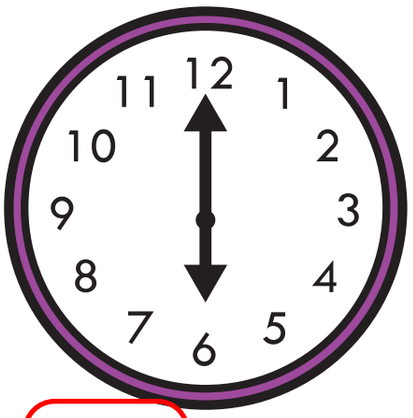

6:00 12:00

© 2007 - 2020 Education.com

Name: _____ Date: _____

Answer Key

On the Half Hour:

Telling Time with Clockwork Cat

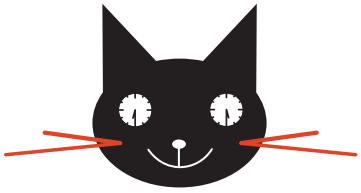

Directions: Write the time. The first problem has been done for you.

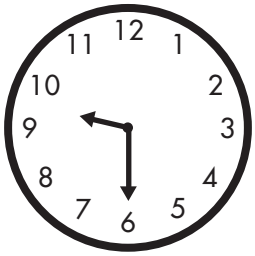

9:30

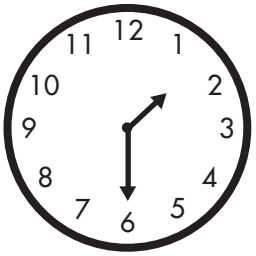

1:30

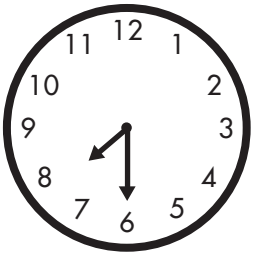

7:30

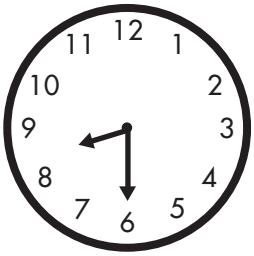

8:30

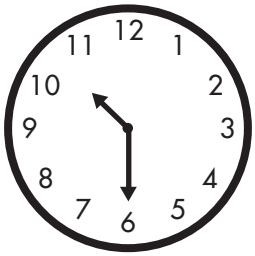

10:30

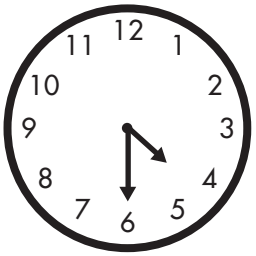

4:30

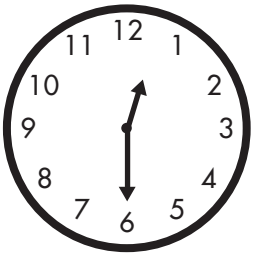

12:30

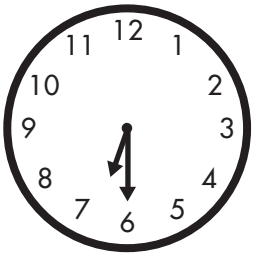

6:30

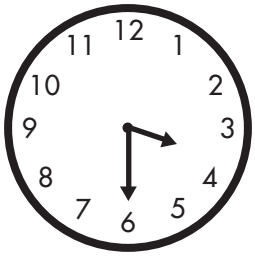

3:30

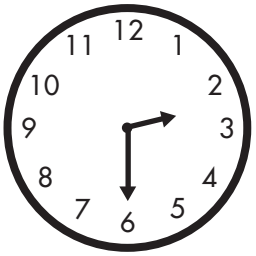

2:30

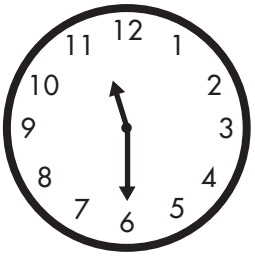

11:30

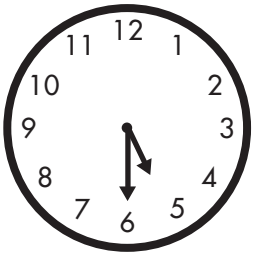

5:30

© 2007 - 2020 Education.com

Name _____ Date _____ ANSWER KEY

Weather Terminology Word Search

A	Y	R	A	I	N	Y	W	H	Z	B	P	A	M	W
P	D	D	J	L	J	Q	A	U	T	A	U	I	R	D
M	N	P	M	C	N	Y	R	H	R	C	L	M	O	P
I	I	N	X	J	S	O	M	T	Y	D	O	Q	B	R
Y	W	S	G	X	D	W	L	U	L	G	D	L	E	E
K	B	H	K	L	D	Y	Q	V	X	T	G	D	D	Q
W	W	X	F	T	C	S	K	Z	V	O	U	O	J	K
Z	K	C	U	L	G	N	I	Z	E	E	R	F	F	F
R	T	Z	O	T	O	H	T	D	J	D	G	W	S	T
S	X	U	J	Q	W	G	F	P	S	V	J	X	P	Y
U	D	A	N	D	F	W	B	U	V	L	H	L	N	D
Y	B	Z	E	U	R	R	R	A	H	Z	G	N	Q	K
C	X	Z	S	I	W	I	H	F	X	K	U	P	Q	S
I	O	V	E	R	C	A	S	T	S	S	P	V	Q	Z
J	W	R	V	F	O	B	P	N	E	C	C	J	O	F

Word Bank:

foggy
overcast
cold
freezing
sunny
windy
warm
mild
rainy
partly cloudy
hot

© 2007 - 2020 Education.com

Name _____ Date _____

Making Inferences

Answers

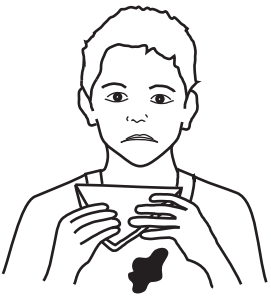

What is happening in the picture? Circle your guess.

The boy has finished eating his sandwich.

The sandwich stained the boy's shirt.

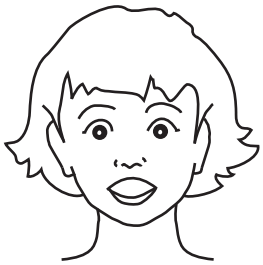

The girl is surprised.

The girl is sad.

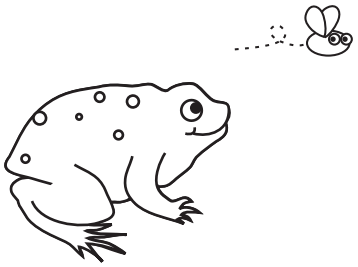

The frog is about to catch the fly.

The frog does not want to catch the fly.

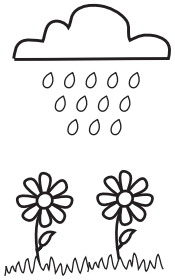

Rain helps the flowers grow.

The flowers will not grow.

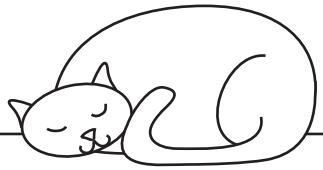

The cat is sleeping quietly.

The cat is having a bad dream.

© 2007 - 2020 Education.com

Name _____ Date _____

WRITING: GRAMMAR & PUNCTUATION

Answer Key

Summer Camp

Fill in the blanks. Use a period, comma, exclamation point, or question mark. In some cases, more than one type of mark can be correct.

Dear Susie__,__

Hi__!__ How are you__?__ I'm having a great time at camp__!__ Everyday I ride horses__,__ play volleyball__,__ and sit around the campfire__.__ I've made many new friends__.__

How is your summer__?__ I can't wait to see you in the fall__!__

Your friend__,__

Julie

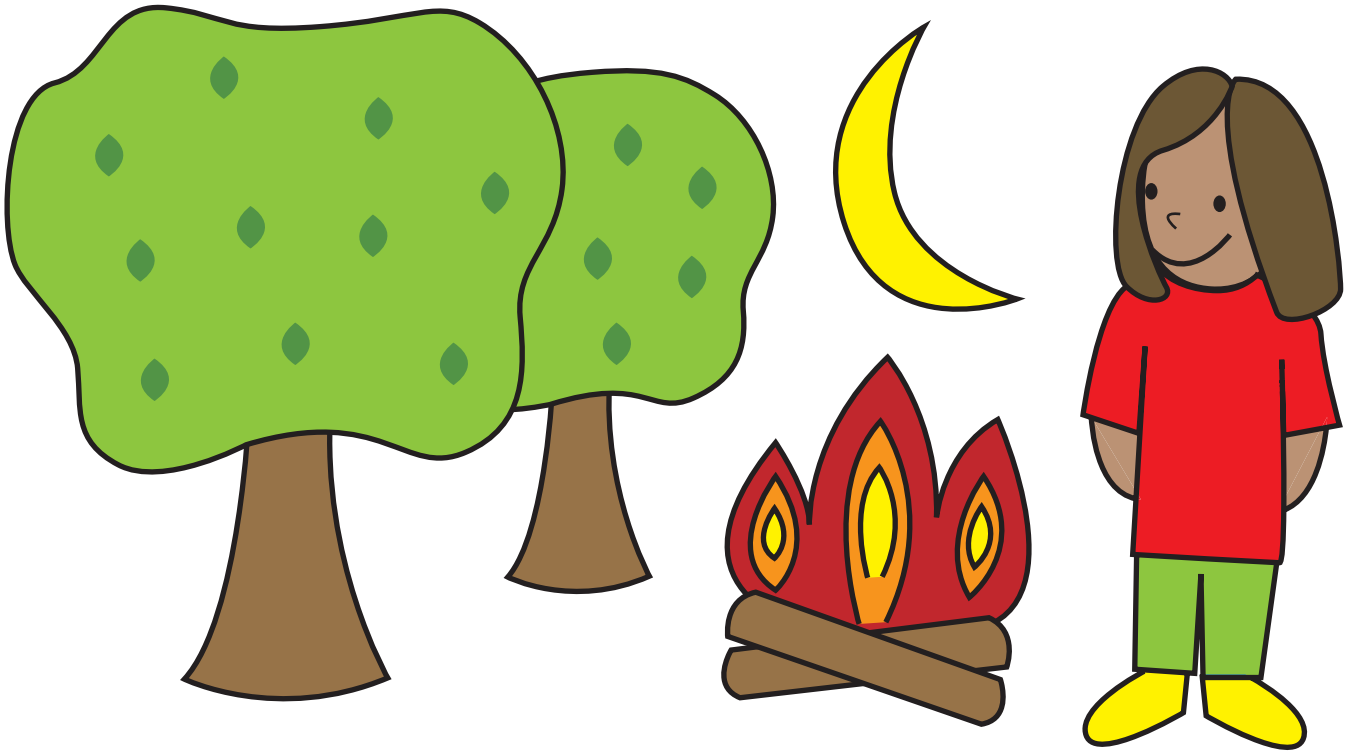

© 2007 - 2020 Education.com

Name _____ Date _____

Sushi Chef

ANSWER KEY

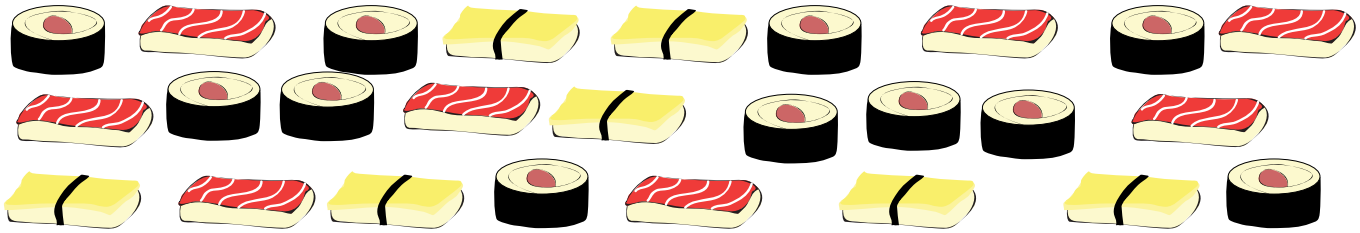

Help the sushi chef record how much sushi he sold in the table below. First count how many of each type of sushi you see below and mark it in the table. Then write it in number form. Finally, answer the questions.

Type of sushi	Tally marks	Number
Tuna roll	𝍸 𝍸 |	11
Salmon sushi	𝍸 |||	8
Egg sushi	𝍸 ||	7

1. Which type of sushi was the most popular?

Tuna roll

2. Which type of sushi was the least popular?

Egg sushi

3. How many more tuna rolls did the chef sell than egg sushi?

4

© 2007 - 2020 Education.com

Name _____

Date _____

Make a Picture Graph
At the Bakery

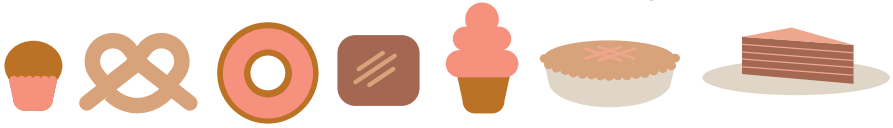

Answer Key

Complete each picture graph. Then answer each question.

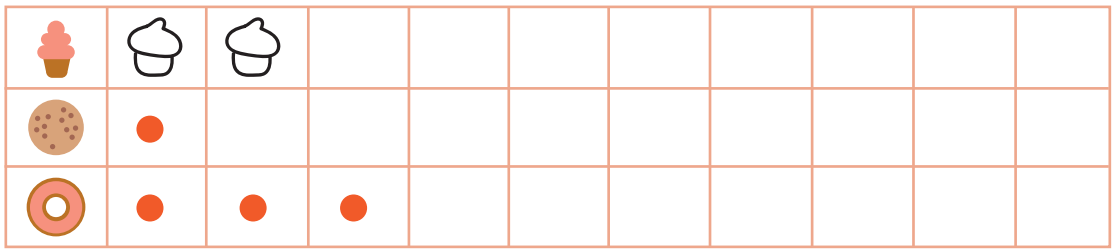

Tommy bought 2 cupcakes, 1 cookie, and 3 doughnuts. How many treats did he buy altogether?

6 treats

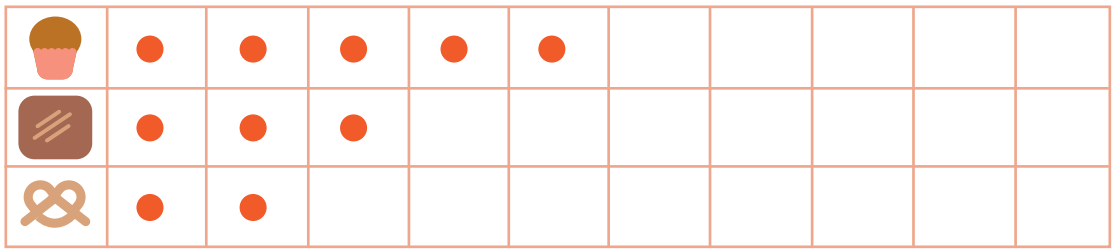

Jamie bought 5 muffins, 3 brownies, and 2 pretzels. How many treats did Jamie buy altogether?

10 treats

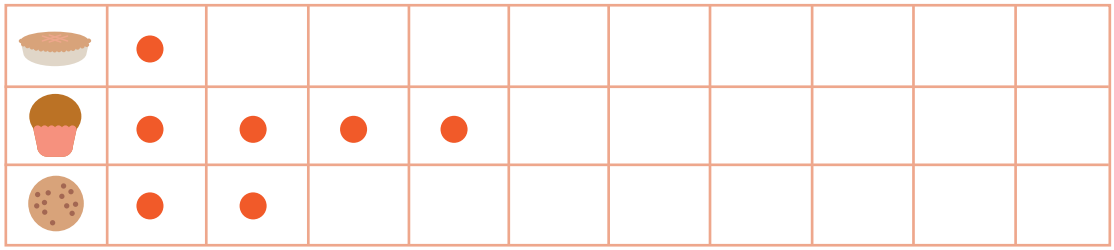

Abi wants to buy 1 pie, 4 muffins, and 2 cookies. How many pastries are there altogether?

7 pastries

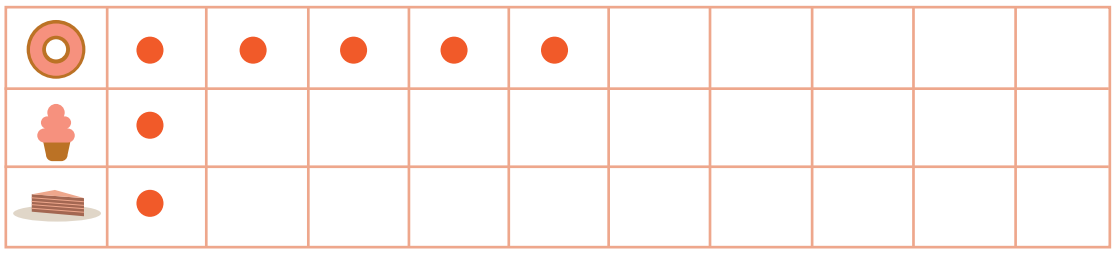

There are 5 doughnuts, 1 cupcake, and 1 piece of cake. How many sweets are there in all?

7 sweets

© 2007 - 2020 Education.com

Name _____ Date _____

Goods or Service?

Answer Key

A service is something someone does for you. Goods are things that you buy.
Write "s" in the box if a person provides a service.
Write "g" in the box if a person makes or sells a good.

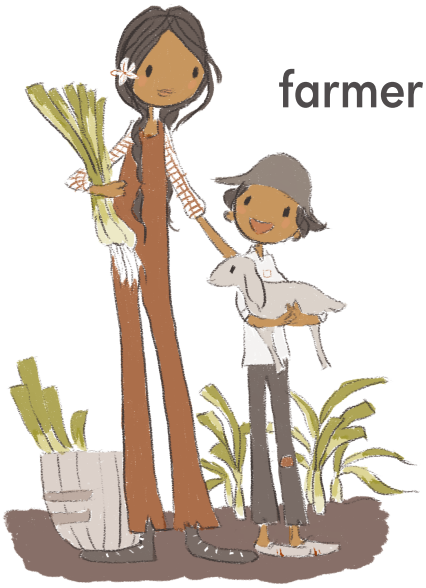

farmer g

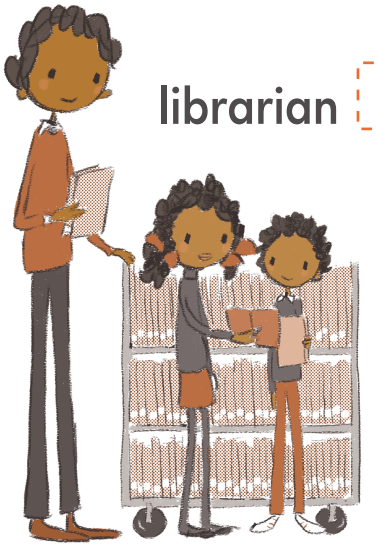

librarian s

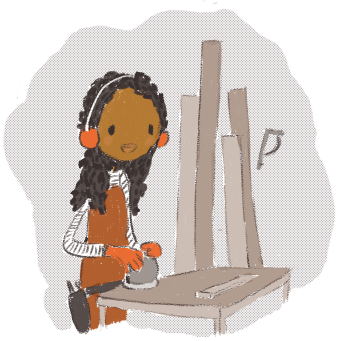

woodworker g

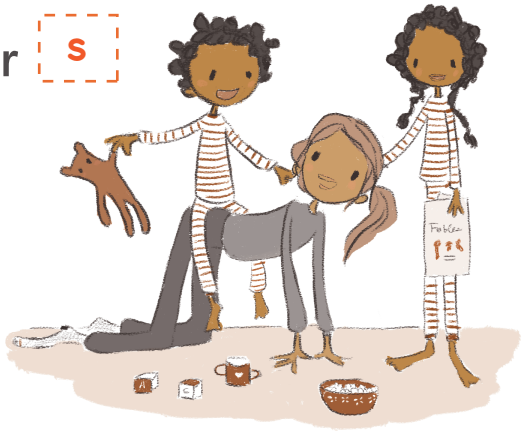

babysitter s

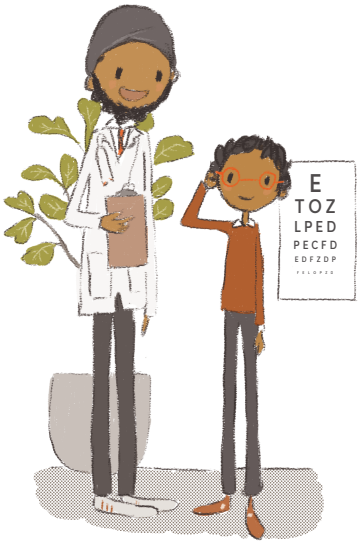

doctor s

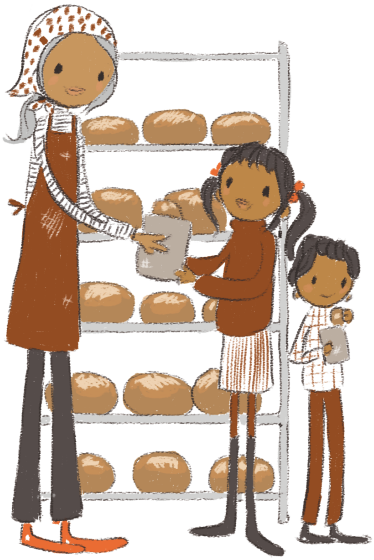

baker g

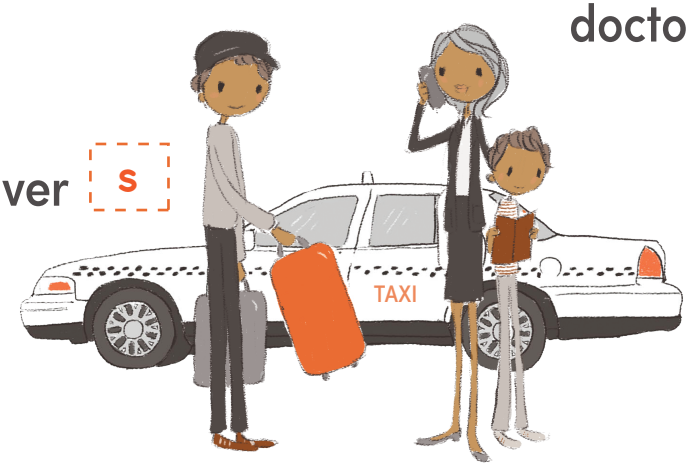

taxi driver s

© 2007 - 2020 Education.com

Name _____ Date _____

Which Is It? Answer Key

Decide whether each text is fiction or nonfiction.
Cut them out and glue them on the correct page.

FICTION	NONFICTION
a tale about a spider and a fly who are friends	a paragraph about what horses eat
a story about a girl who gets super powers	a book about the water cycle

© 2007 - 2020 Education.com

Name: _____ **Answers** Date: _____

It's the Opposite

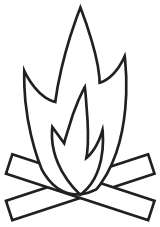

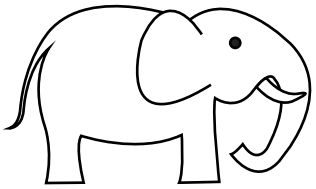

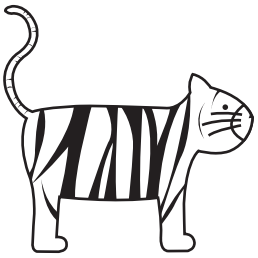

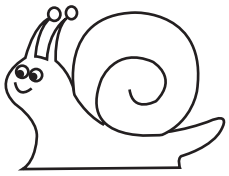

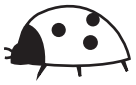

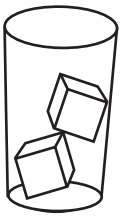

Draw lines to match the opposite words.

Hot	Short
Big	Slow
Tall	Hard
Fast	Low
Soft	Small
High	Cold

Now pick a pair of opposite words.
Write sentences using the words below.

Answers may vary.

© 2007 - 2020 Education.com

Name: _____

Date: _____

BEGINNING BAR GRAPHS:

Favorite Sports Answer Key

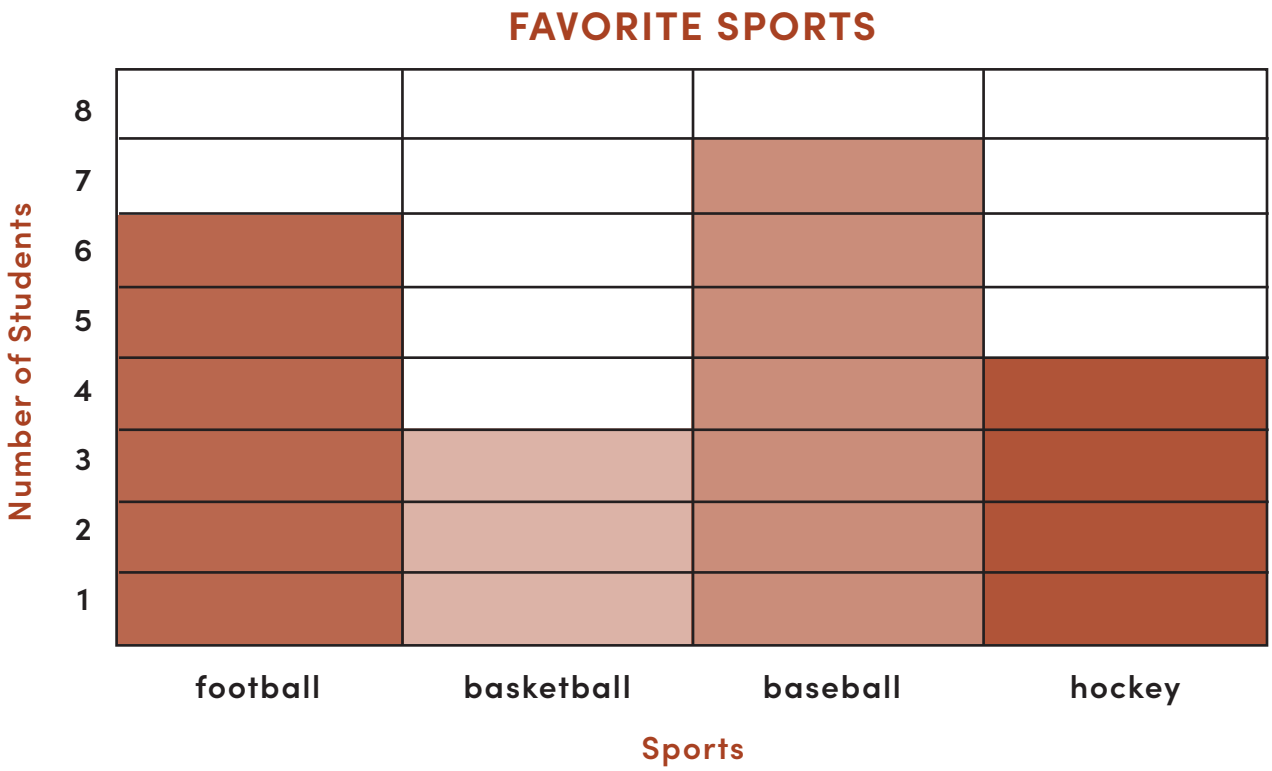

Use the bar graph to answer the questions.

1. How many students like football? six

2. How many students like baseball? seven

3. How many students like basketball? three

4. How many students like hockey? four

© 2007 - 2020 Education.com

Answer Key

Name _____

Create a Bar Graph: Favorite Picnic Spots

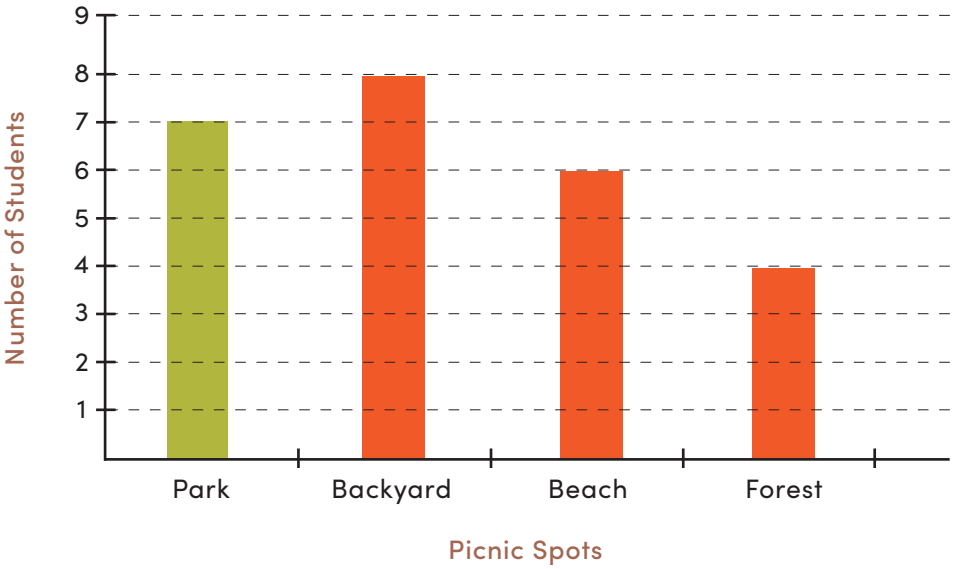

Date _____

Based on the information given, fill out the table.
Then complete the bar chart and answer the questions.

A group of students were asked what their favorite picnic spots are:

Park 𝍸 II

Backyard 𝍸 III

Beach 𝍸 I

Forest IIII

Picnic Spots	Students
Park	7
Backyard	8
Beach	6
Forest	4

What is the most popular picnic spot? Backyard

Which picnic spot is the least popular? Forest

© 2007 - 2020 Education.com

Who Belongs in the Desert?

Name_____

Date_____

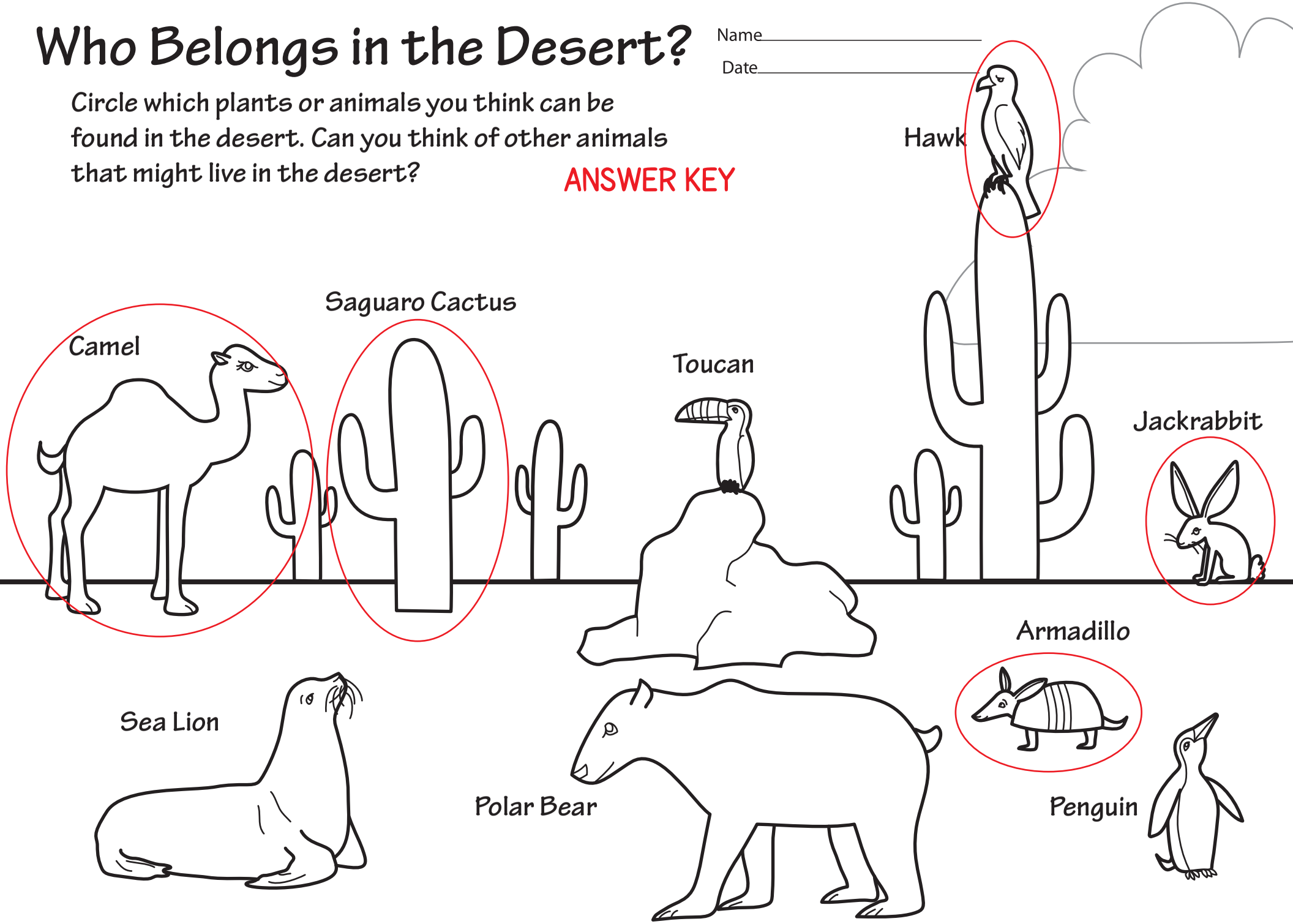

Circle which plants or animals you think can be found in the desert. Can you think of other animals that might live in the desert?

ANSWER KEY

© 2007 - 2020 Education.com